Name - _ _ _ _ _ _ _ _ _ Start time - _ _ : _ _ End time - _ _ : _ _

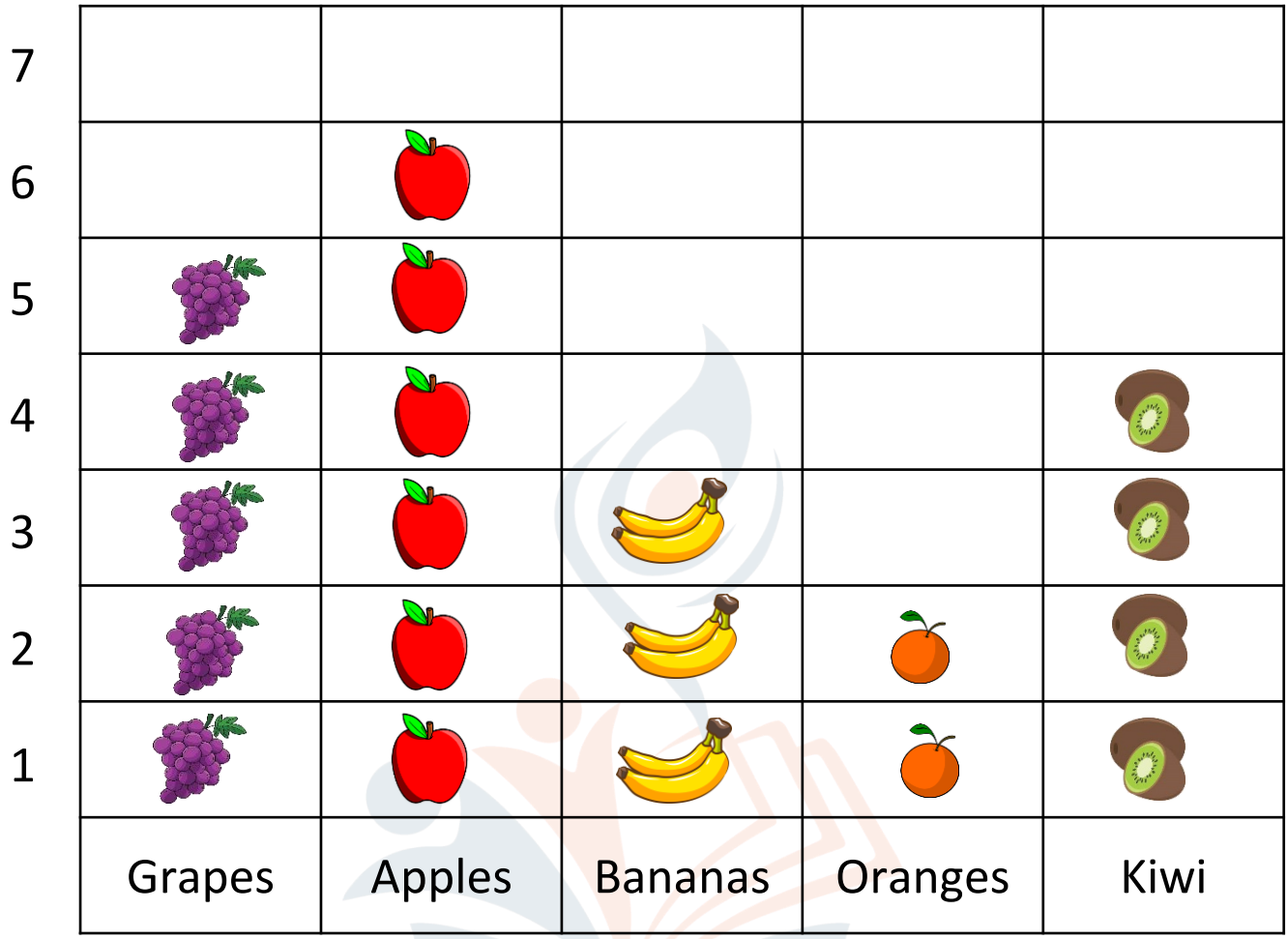

Miss Betty asked class to bring in a fruit for morning break. This graph shows the fruit the children had brought.

1. How many children brought apples ? _____

2. How many children brought oranges? _____

3. Which fruit did only two children bring? _____

4. How many bananas were brought? _____

1 2 3 4 5 6 7 8 9