# Basic Subtraction

Name - _ _ _ _ _ _ _ _ _ Start time - _ _ : _ _ End time - _ _ : _ _

Count the objects, then cross out the number of object you need to subtract. How many do you have left? Write in the box.

| | | |
|---|---|---|
| 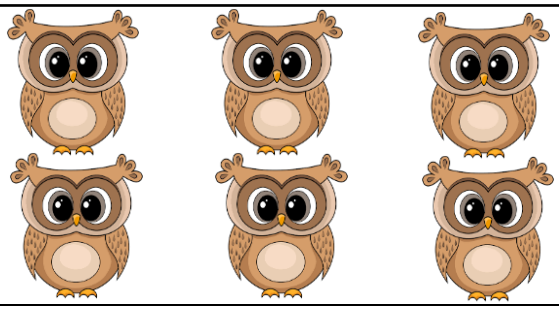 | 6 – 3 = | |
| 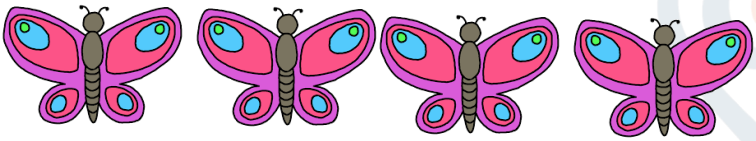 | 4 – 1 = | |
| 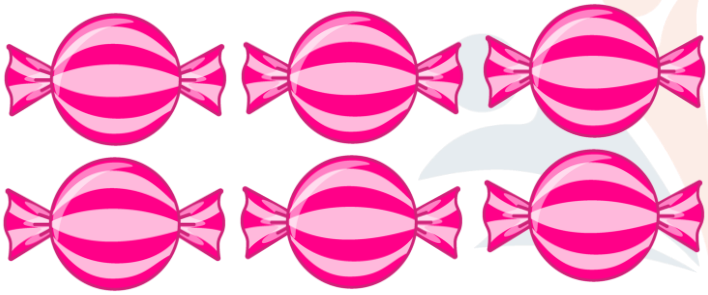 | 6 – 1 = | |
| 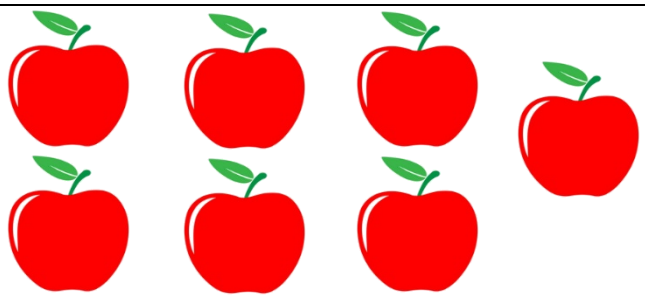 | 7 – 2 = | |
| 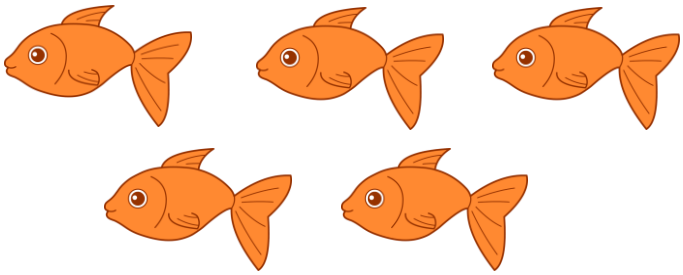 | 5 – 4 = | |

1 2 3 4 5 6 7 8 9