Basic Subtraction

Name - _ _ _ _ _ _ _ _ _ Start time - _ _ : _ _ End time - _ _ : _ _

Count, subtract and circle the correct number.

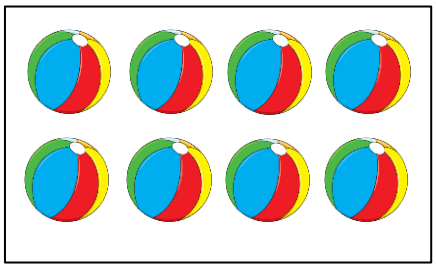

– 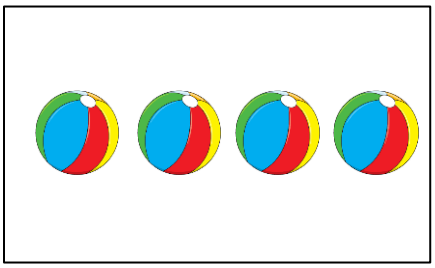 = 1 4 2

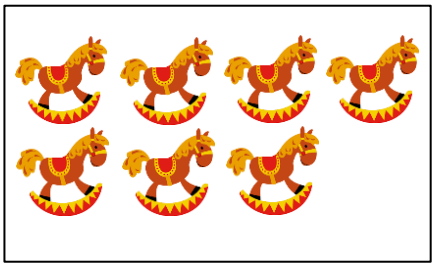

– 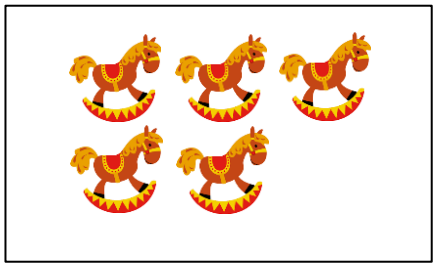 = 9 1 2

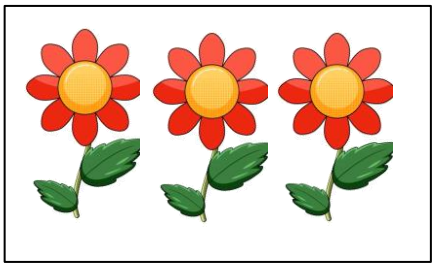

– 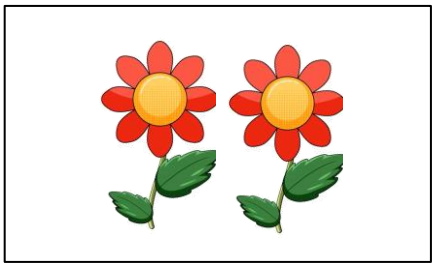 = 2 7 5

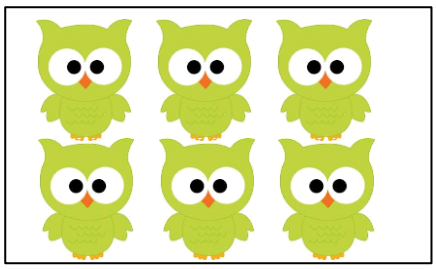

– 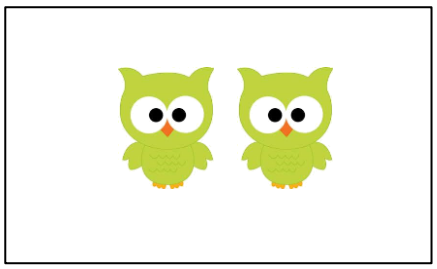 = 6 4 8

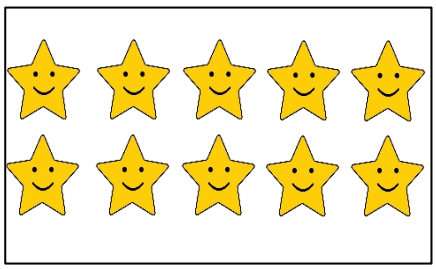

– 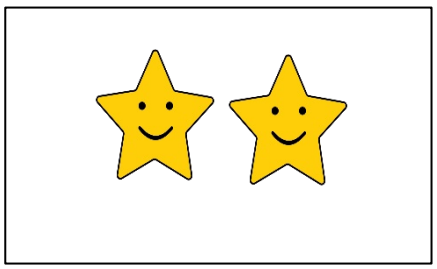 = 9 7 8

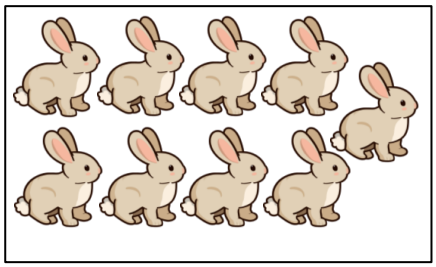

– 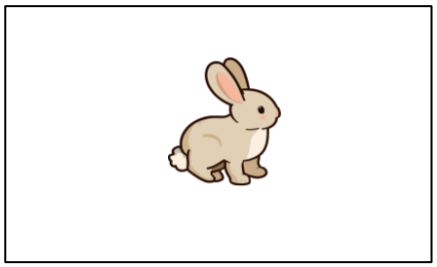 = 0 4 8

1 2 3 4 5 6 7 8 9