Basic Subtraction

Name - _ _ _ _ _ _ _ _ _ Start time - _ _ : _ _ End time - _ _ : _ _

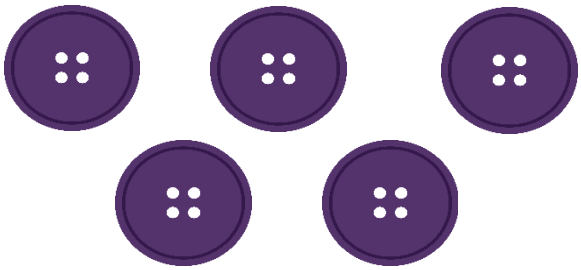

Cross out the buttons to find the answer.

5 - 3 =

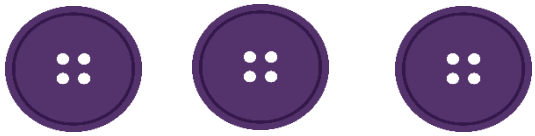

3 - 1 =

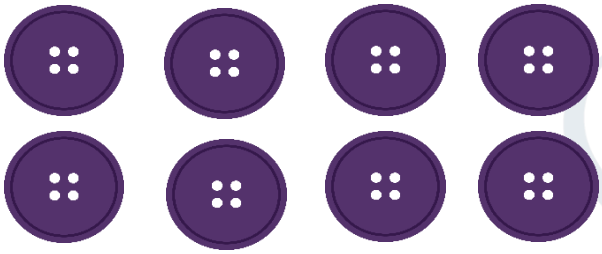

8 - 2 =

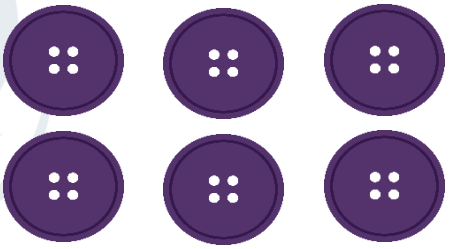

6 - 2 =

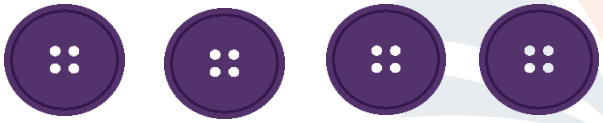

4 - 2 =

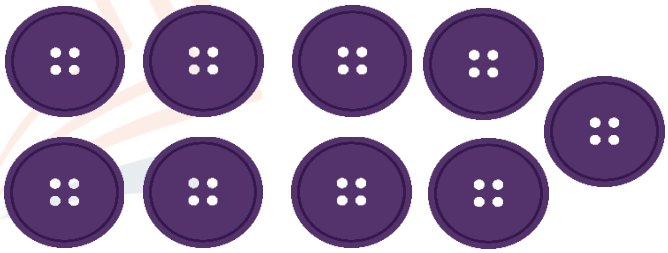

9 - 4 =

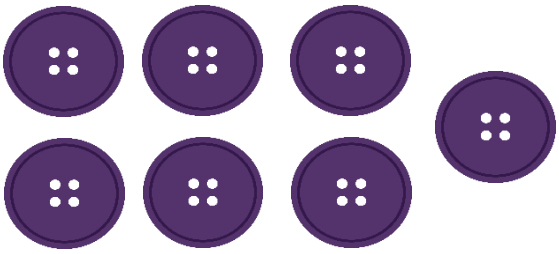

7 - 1 =

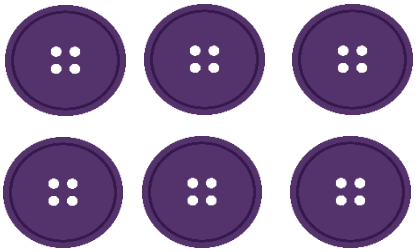

6 - 3 =

1 2 3 4 5 6 7 8 9