

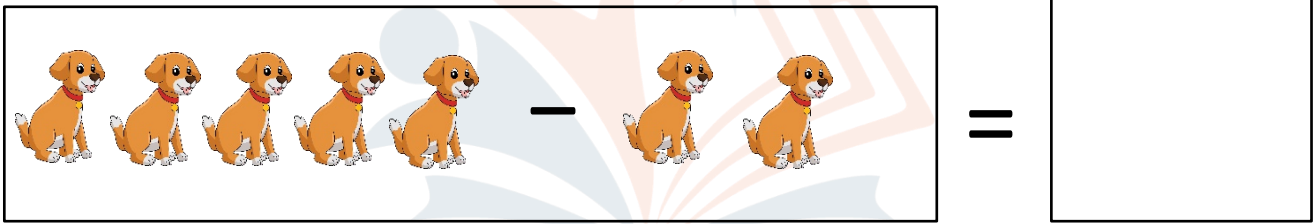




Name - _____

Start time - ___ : ___

End time - ___ : ___

Subtract the following.



1 2 3 4 5 6 7 8 9