Basic Subtraction

Name - _ _ _ _ _ _ _ _ _ Start time - _ _ : _ _ End time - _ _ : _ _

Cross out the correct number of circles to solve each subtraction.

3 – 2 = ☐	● ● ●
5 – 3 = ☐	● ● ● ● ●
9 – 1 = ☐	● ● ● ● ● ● ● ● ●
6 – 4 = ☐	● ● ● ● ● ●
2 – 1 = ☐	● ●
8 – 7 = ☐	● ● ● ● ● ● ● ●
10 – 2 = ☐	● ● ● ● ● ● ● ● ● ●

1 2 3 4 5 6 7 8 9