Basic Addition

Name - _ _ _ _ _ _ _ _ _ Start time - _ _ : _ _ End time - _ _ : _ _

Count, sum and circle the correct number.

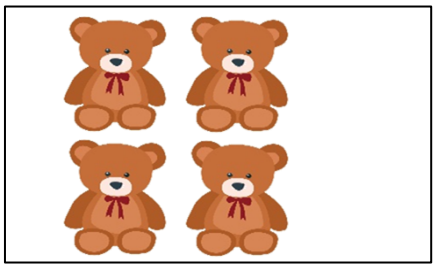
+
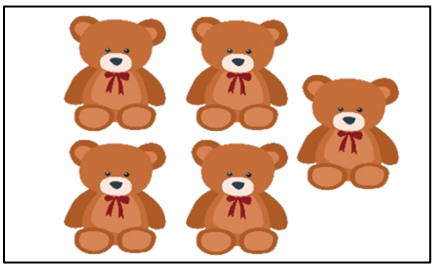
= 7 8 9

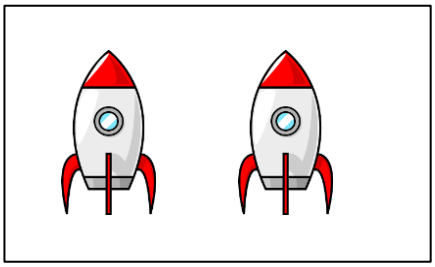
+
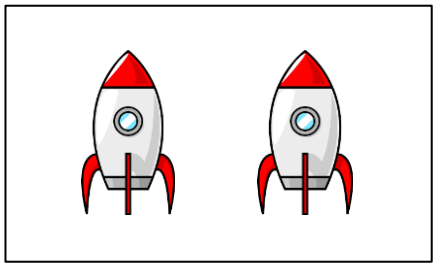
= 4 6 2

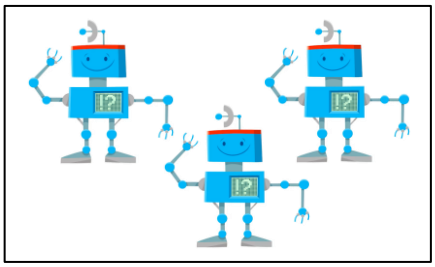
+
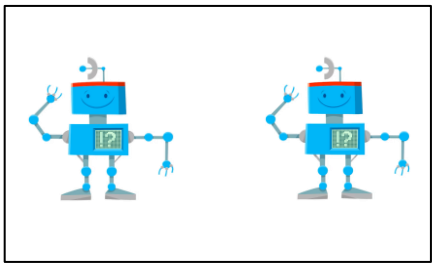
= 2 7 5

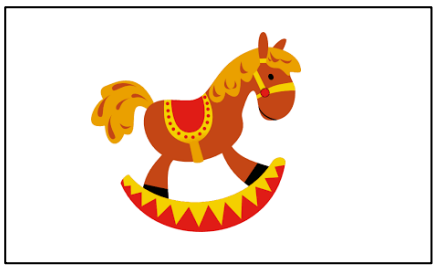
+
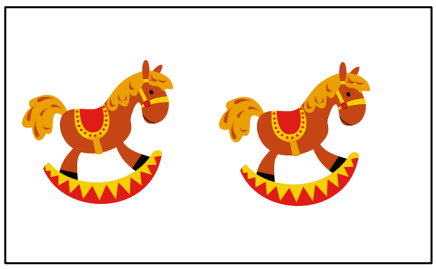
= 2 3 1

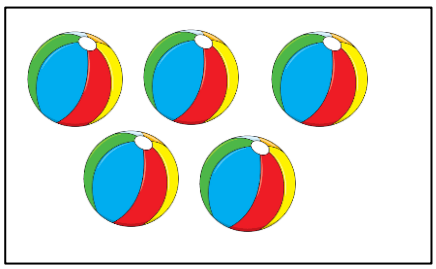
+
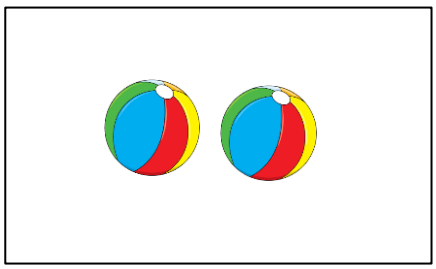
= 9 7 5

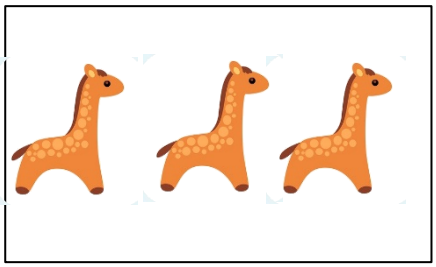
+
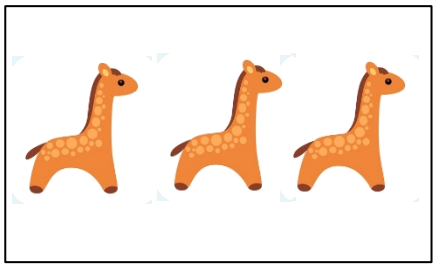
= 6 7 8

1 2 3 4 5 6 7 8 9