Basic Addition

Name - _ _ _ _ _ _ _ _ _ Start time - _ _ : _ _ End time - _ _ : _ _

Add circle to make ten. Write how many too complete the equations.

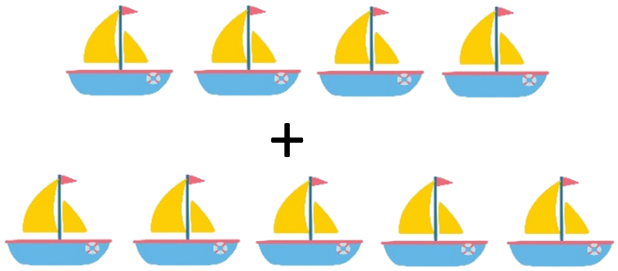

4 + 5 = _____

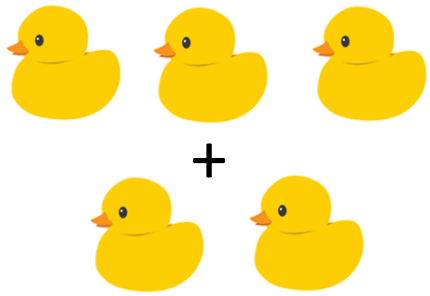

3 + 2 = _____

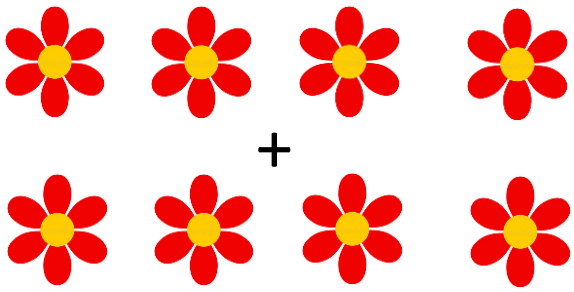

4 + 4 = _____

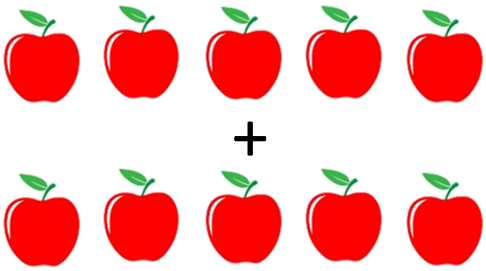

5 + 5 = _____

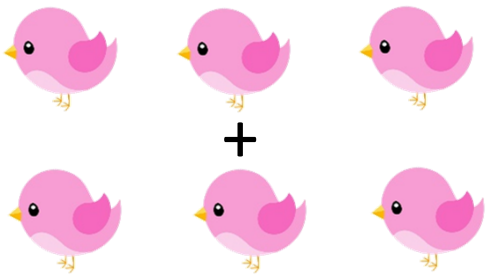

3 + 3 = _____

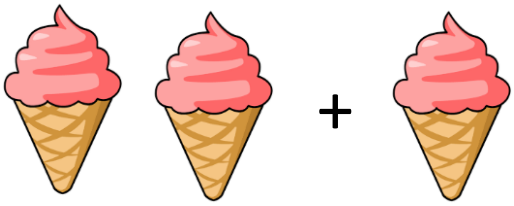

2 + 1 = _____

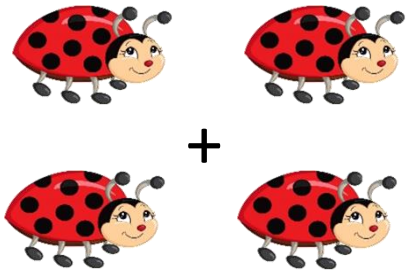

4 + 5 = _____

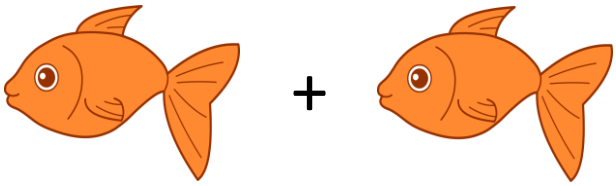

4 + 5 = _____

1 2 3 4 5 6 7 8 9