Numeric subtraction

Name - _ _ _ _ _ _ _ _ _ Start time - _ _ : _ _ End time - _ _ : _ _

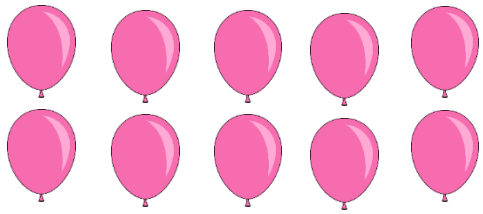

Subtract the given numbers by crossing out the objects .

10 - 2 = ☐

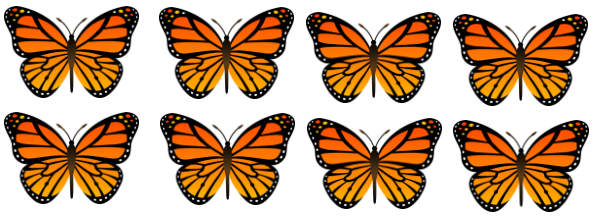

8 - 3 = ☐

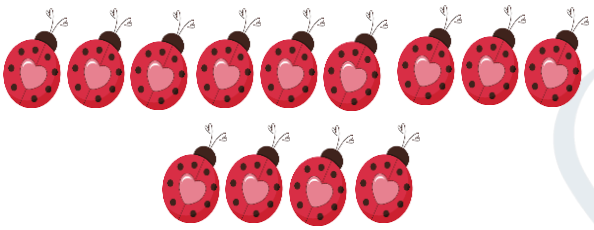

13 - 4 = ☐

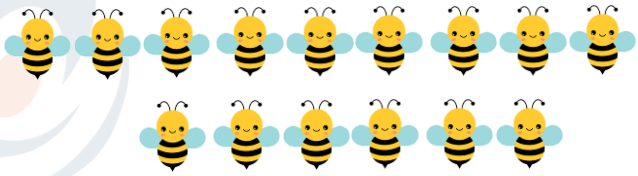

15 - 9 = ☐

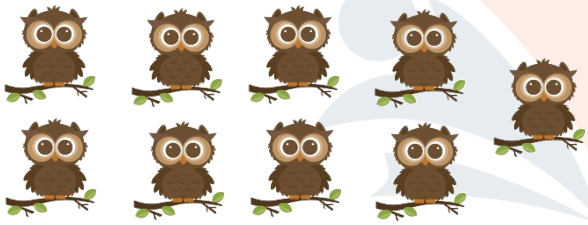

9 - 5 = ☐

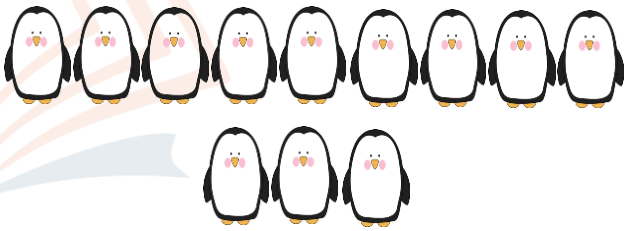

12 - 6 = ☐

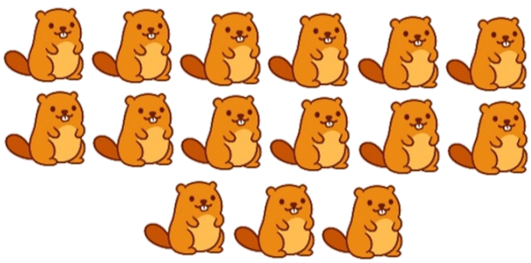

15 - 6 = ☐

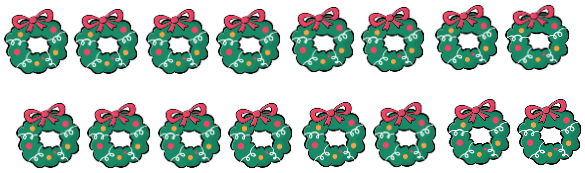

16 - 8 = ☐

1 2 3 4 5 6 7 8 9