Name - _ _ _ _ _ _ _ _ _ Start time - _ _ : _ _ End time - _ _ : _ _

Draw or label each shape and write how many sides and corners it has in the table below.

Shape	Name	Number of sides	Numberof corners
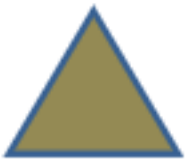	Triangle	3	3
	Circle		
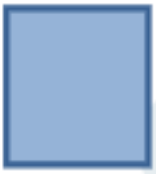			
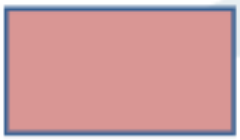			
	Hexagon		
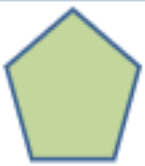			
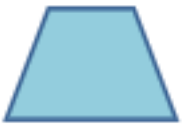			

1 2 3 4 5 6 7 8 9