Name - _ _ _ _ _ _ _ _ _ Start time - _ _ : _ _ End time - _ _ : _ _

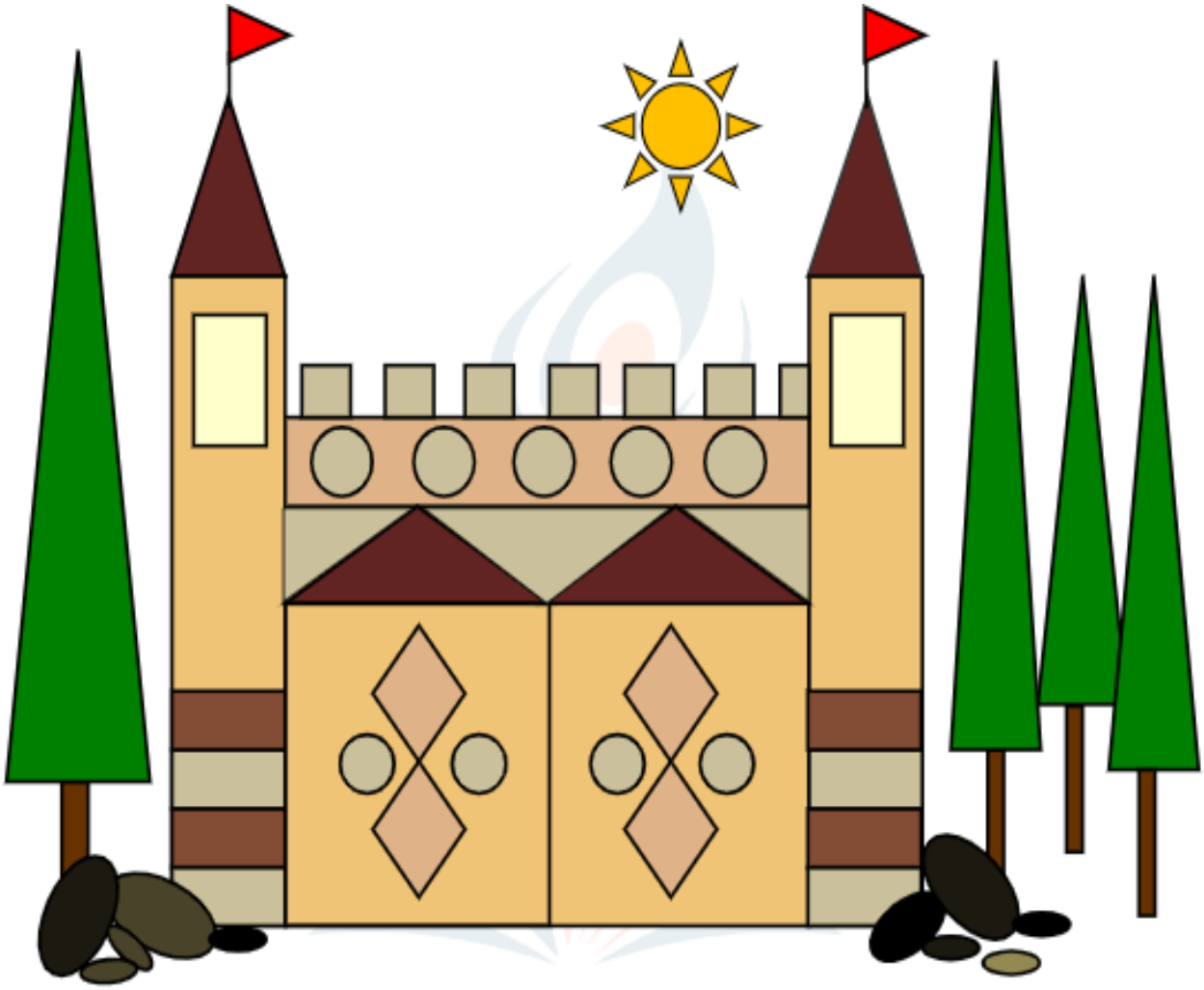

Count the shapes and write them in the spaces below.

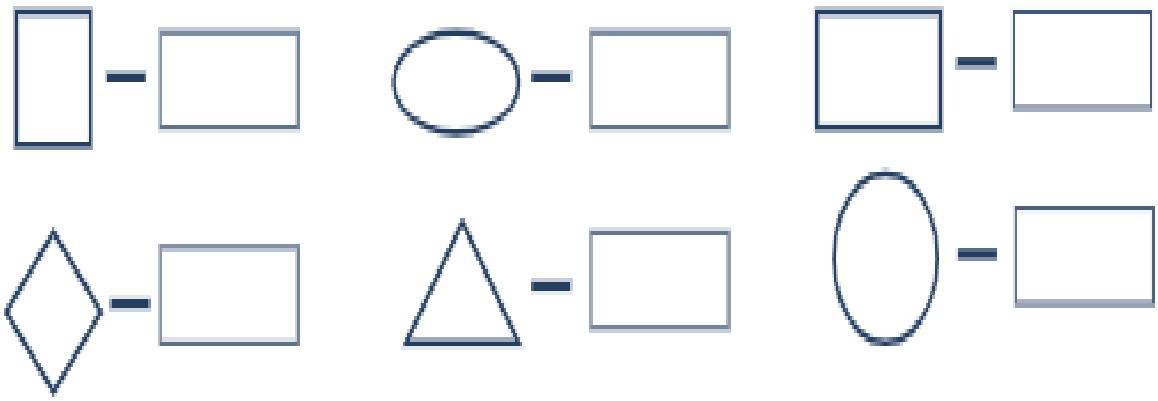

1 2 3 4 5 6 7 8 9