Name - _ _ _ _ _ _ _ _ _ Start time - _ _ : _ _ End time - _ _ : _ _

Identify the solid shapes choosing their names from the word box.

Cube	pyramid	cuboid
Cone	sphere	cylinder

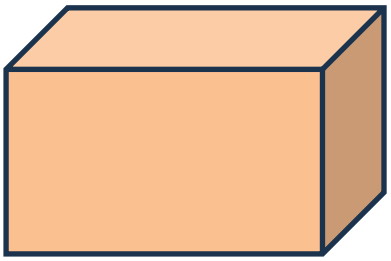

_____

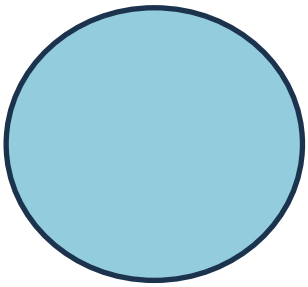

_____

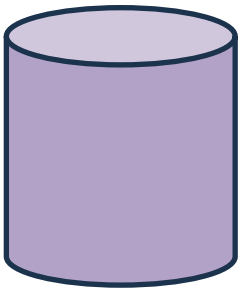

_____

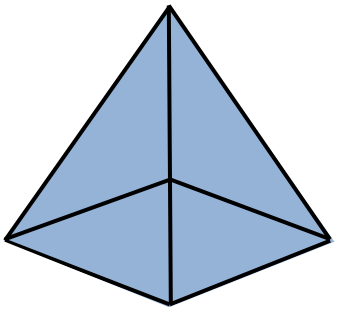

_____

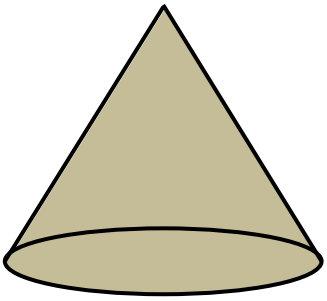

_____

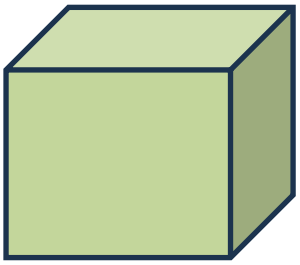

_____

1 2 3 4 5 6 7 8 9