Geometric shapes

Name - _ _ _ _ _ _ _ _ _ Start time - _ _ : _ _ End time - _ _ : _ _

Circle the correct word to describe each shape.

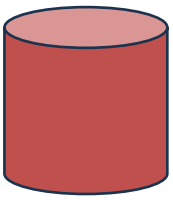	Cube	Cone	Cylinder
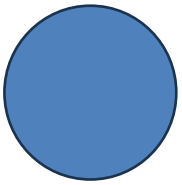	Pyramid	Cube	Sphere
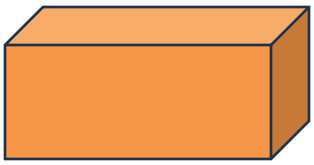	Cone	Cuboid	Pyramid
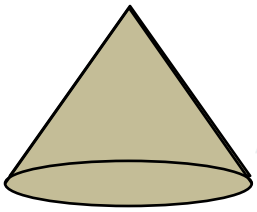	Cone	Sphere	Rectangular prism
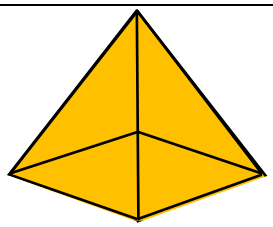	Cube	Pyramid	Rectangular prism
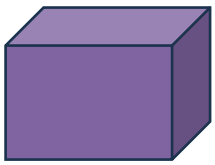	Sphere	Cylinder	Cube
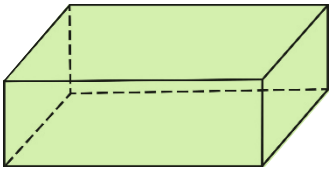	Rectangular prism	Pyramid	Cylinder

1 2 3 4 5 6 7 8 9