Clock reading skills

Name - _ _ _ _ _ _ _ _ _ Start time - _ _ : _ _ End time - _ _ : _ _

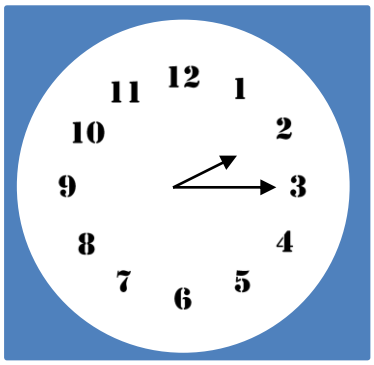

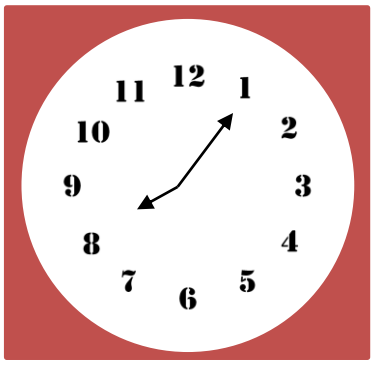

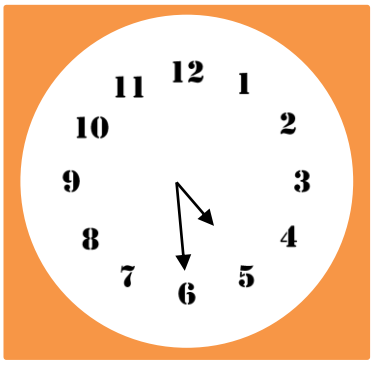

Draw a line to match the clocks that show the same time.

8 : 10

5 : 30

2 : 15

12 : 40

11 : 10

10 : 25

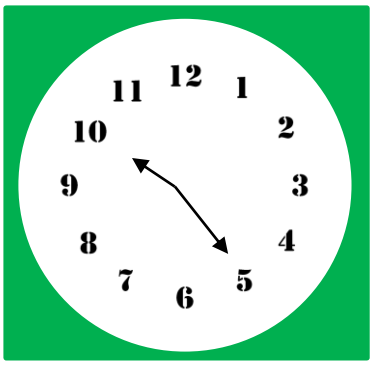

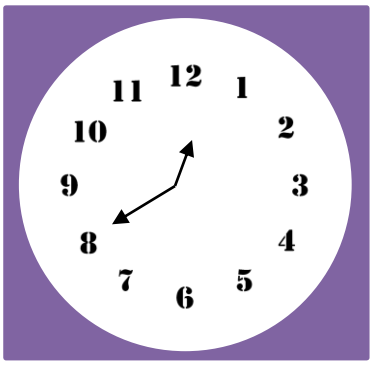

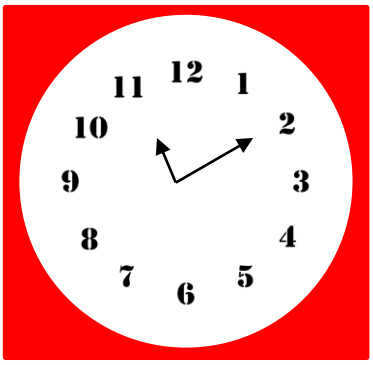

1 2 3 4 5 6 7 8 9