Name - _ _ _ _ _ _ _ _ Start time - _ _ : _ _ End time - _ _ : _ _

Name the quadrilaterals :

1) 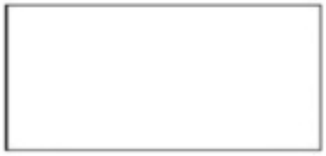

_____

2) 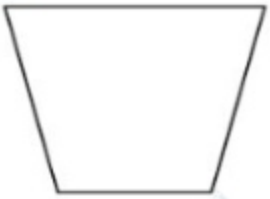

_____

3) 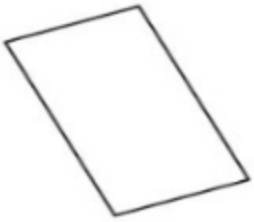

_____

4) 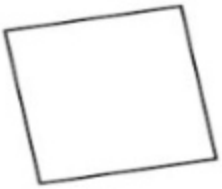

_____

5) 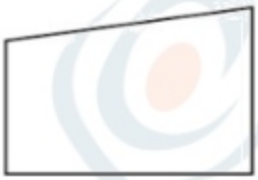

_____

6) 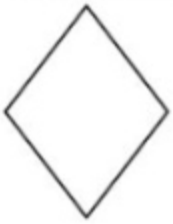

_____

7) 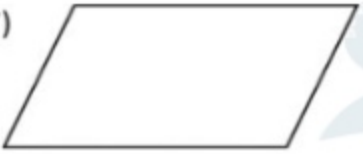

_____

8) 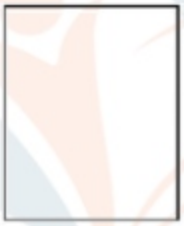

_____

9) 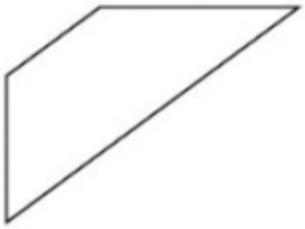

_____

10) 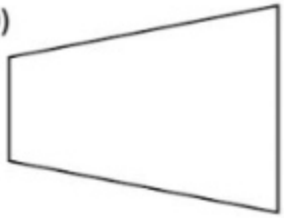

_____

11) 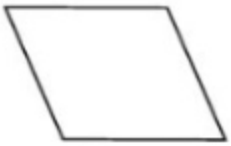

_____

12) 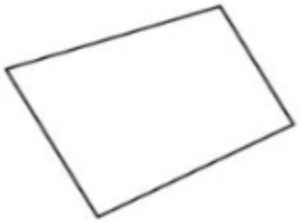

_____

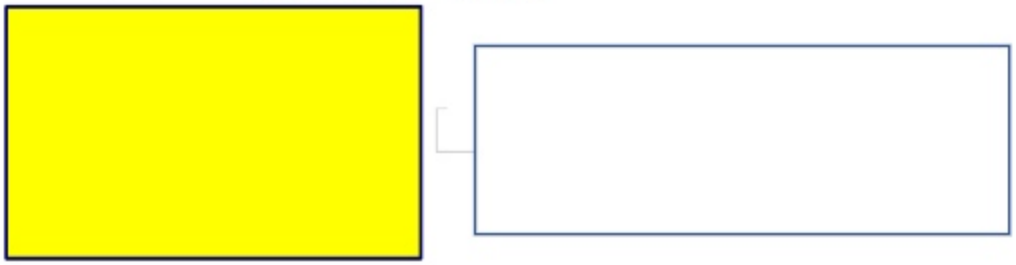

CHALLENGE

Perimeter = 50 cm

4 cm

1 2 3 4 5 6 7 8 9