Name - _ _ _ _ _ _ _ _ Start time - _ _ : _ _ End time - _ _ : _ _

Identify each of the following triangles based on their given side lengths

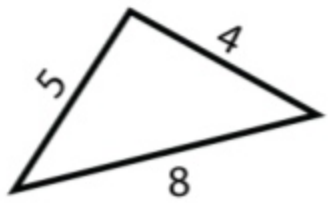	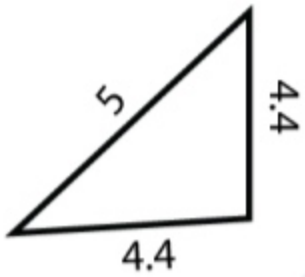	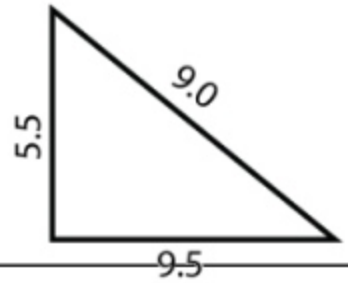
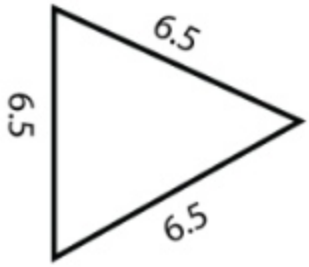	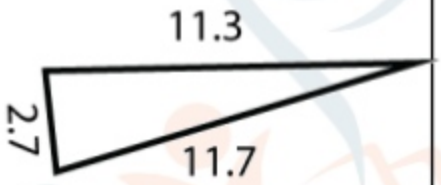	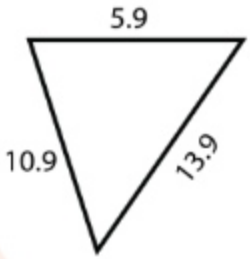
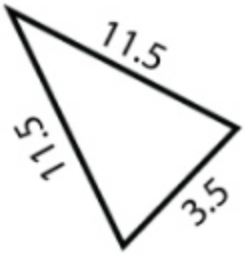	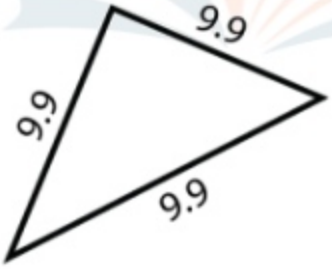	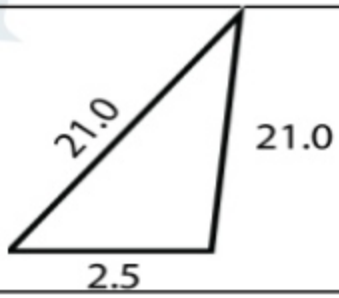

CHALLENGE Decide whether it is possible to draw a triangle with these lengths. If it is possible, state the type of triangle.

- 5 cm, 5 cm, 5 cm = _____
- 4 cm, 7 cm, 6 cm = _____

1 2 3 4 5 6 7 8 9