Name - _ _ _ _ _ _ _ _ Start time - _ _ : _ _ End time - _ _ : _ _

Identify each triangle based on their angles :

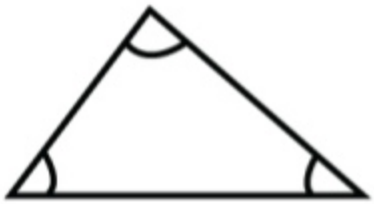	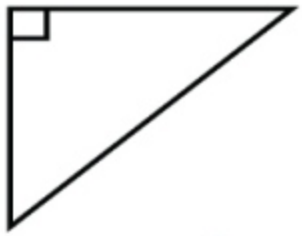	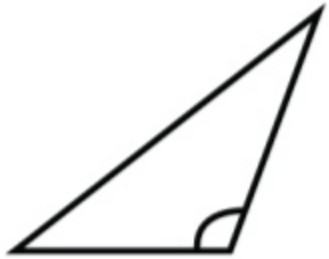
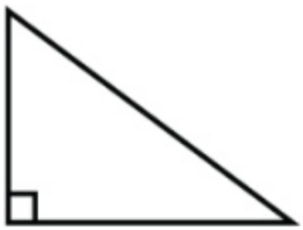	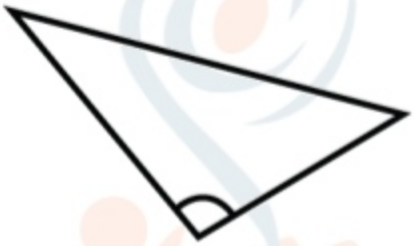	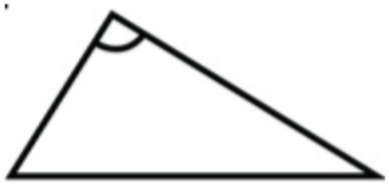
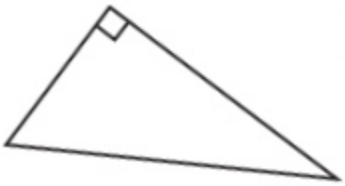	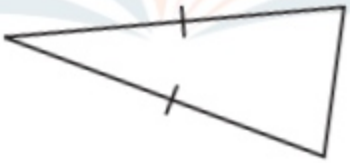	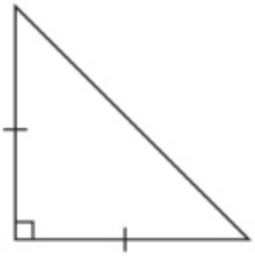

CHALLENGE Decide whether it is possible to draw a triangle with these lengths. If it is possible, state the type of triangle.

- 6 cm, 3 cm, 6 cm : _ _ _ _ _ _ _ _ _ _ _ _ _ _ _ _
- 4 cm, 8 cm, 4 cm : _ _ _ _ _ _ _ _ _ _ _ _ _ _ _ _

1 2 3 4 5 6 7 8 9