

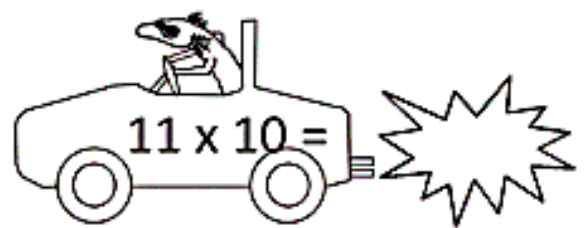





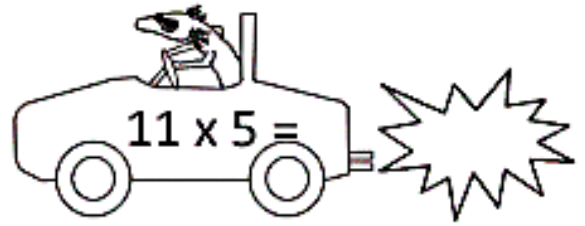



Name - _____

Start time - ____ : ____

End time - ____ : ____

Complete the following multiplications.



1

2

3

4

5

6

7

8

9