Name - _ _ _ _ _ _ _ _ Start time - _ _ : _ _ End time - _ _ : _ _

Fill out the venn diagram below using the sets A and B given in each problems:

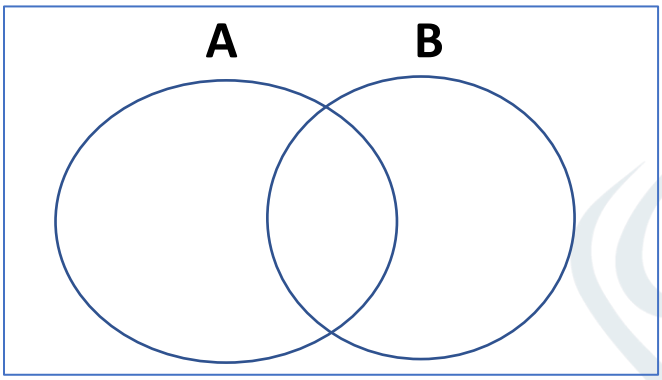

A : { 18, 9, 45, 27, 36}
B : {3, 6, 12, 9, 18}

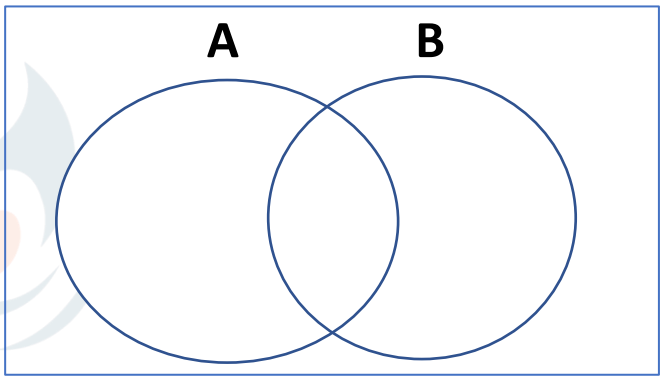

A : { 21, 32, 40, 48, 50}
B : {22, 30, 40, 50, 55}

The Venn diagram below represents the information. Answer the questions that follow.

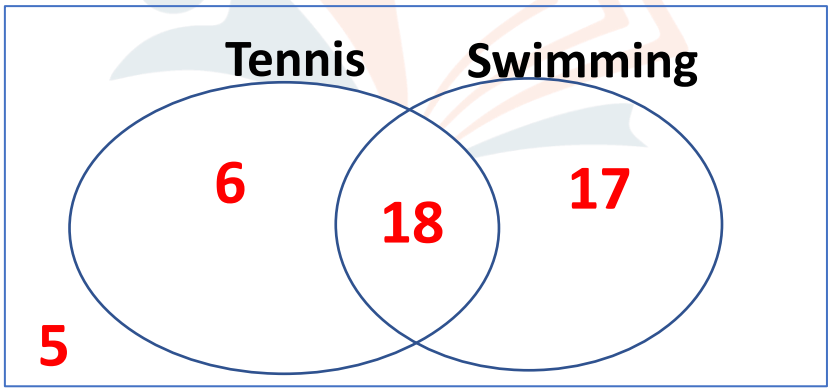

1. How many students do not like either tennis or swimming?

   _____

2. How many students like swimming? ____
3. How many students like tennis ? ____
4. How many students like both tennis and swimming? ____

1 2 3 4 5 6 7 8 9