Data and graphs

Name - _ _ _ _ _ _ _ _ Start time - _ _ : _ _ End time - _ _ : _ _

Fill out the venn diagram below using the sets A and B given in each problems:

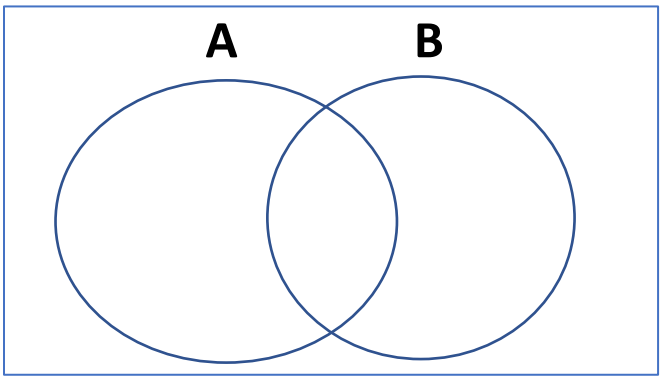

A : { 10, 14, 16, 20, 18}
B : {14,16, 0, 4, 2}

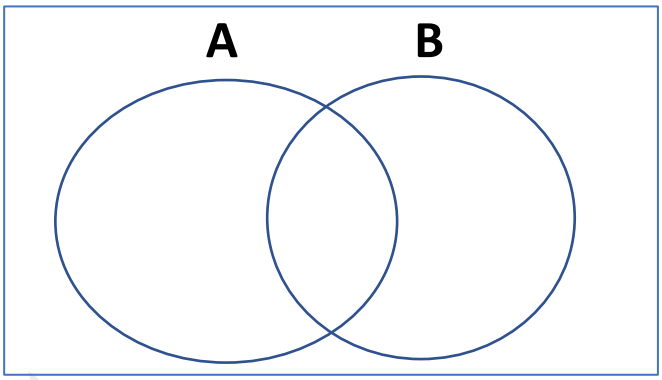

A : { 7, 9, 15, 6, 5}
B : {19, 9, 7, 22, 20}

The Venn diagram below represents the information. Answer the questions that follow.

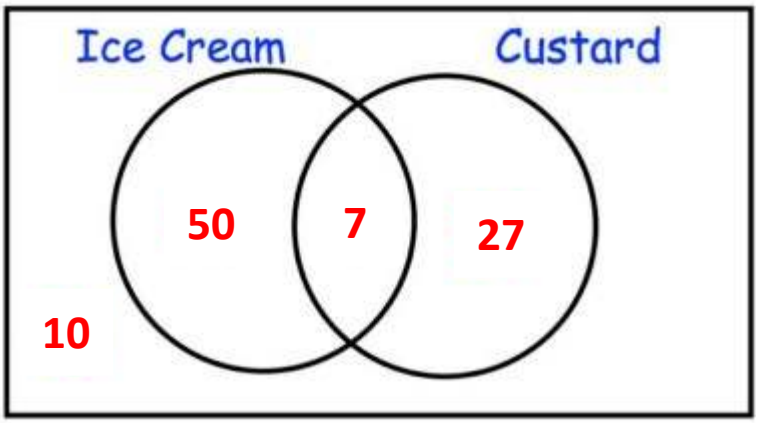

(a) How many guests had ice cream? _____

(b) How many guests neither had ice cream nor custard? _____

(c) How many guests had custard ? _____

(d) How many guests were at the birthday party? _____

(e) How many guests had both ice cream and custard? _____

1 2 3 4 5 6 7 8 9