Data and graphs

Name - _ _ _ _ _ _ _ _ Start time - _ _ : _ _ End time - _ _ : _ _

Put the letters representing each shape in the correct places in these Venn diagrams:

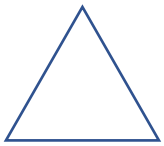	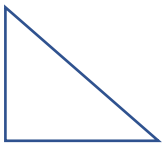	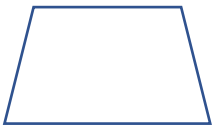	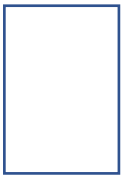	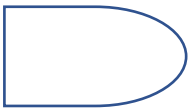	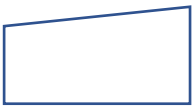
A	B	C	D	E	F

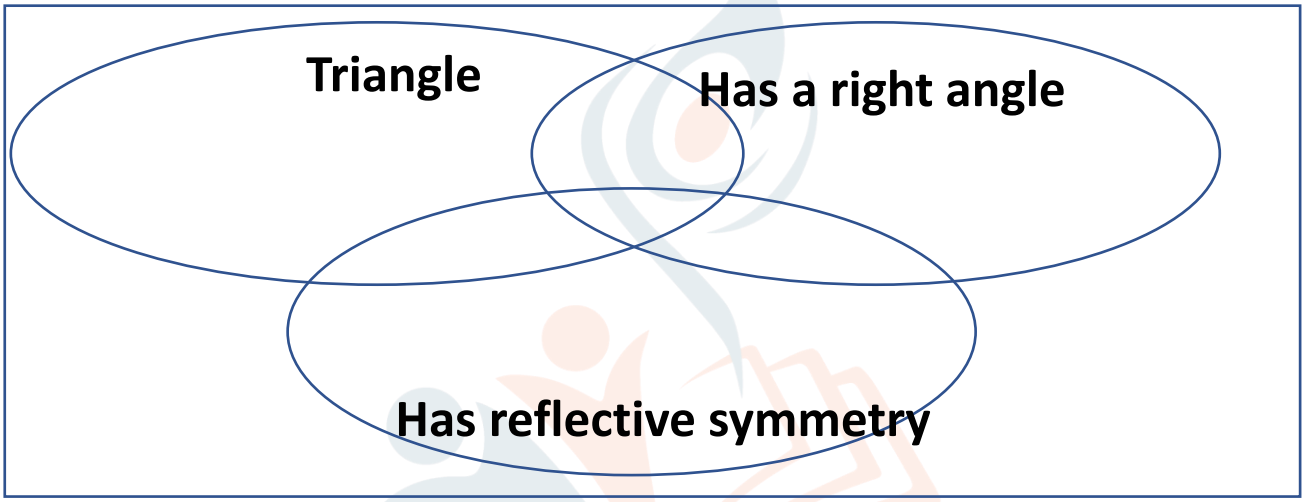

Put the number in the correct places in these Venn diagrams:

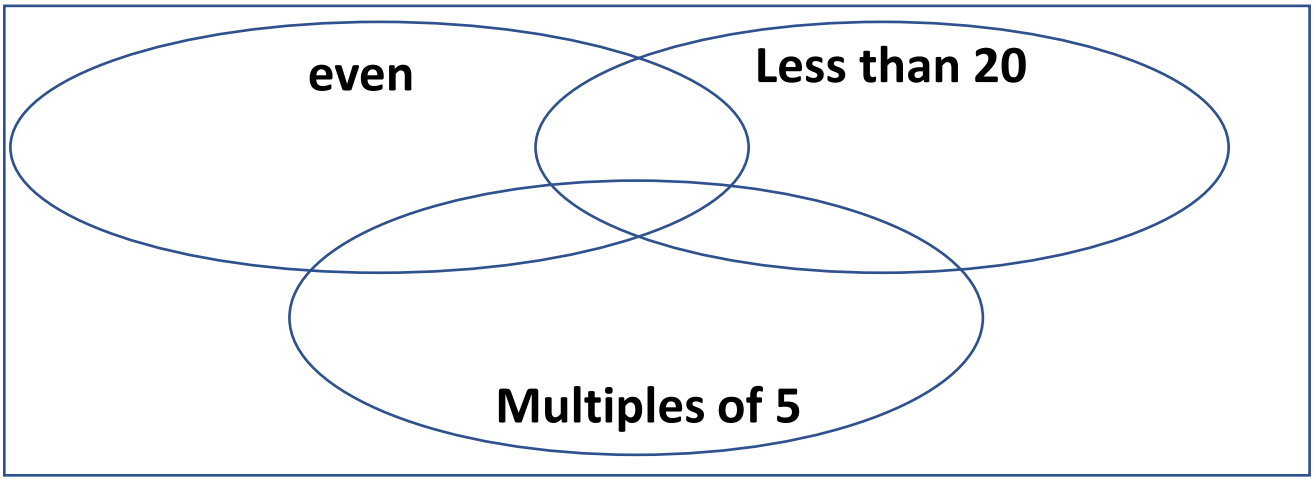

10	16	22	11	33	25	12	30

1 2 3 4 5 6 7 8 9