Angles

Name - _ _ _ _ _ _ _ _ Start time - _ _ : _ _ End time - _ _ : _ _

Measure and classify each angle using a protractor.

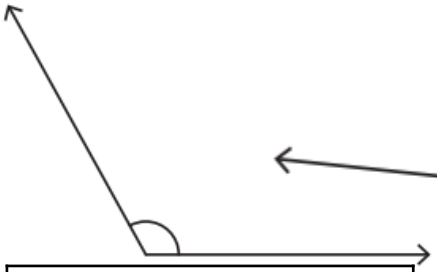

Measure :
Angle :

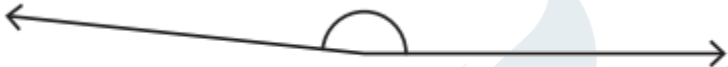

Measure :
Angle :

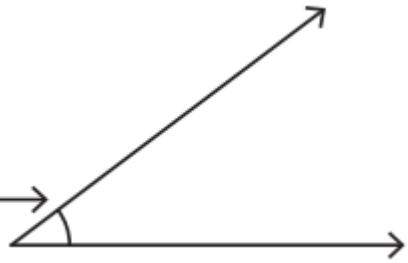

Measure :
Angle :

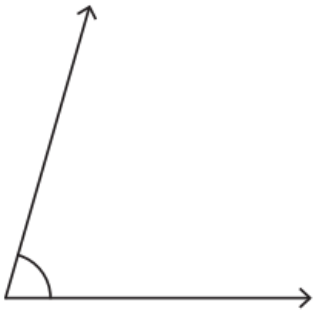

Measure :
Angle :

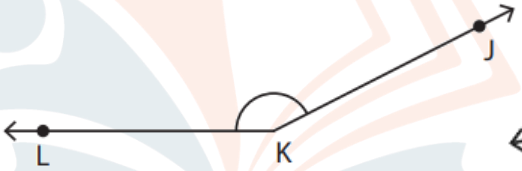

Measure :
Angle :

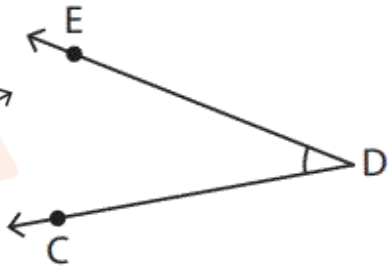

Measure :
Angle :

Draw angle using a protractor and write its measurement too:

80^0

153^0

1 2 3 4 5 6 7 8 9