Name - _ _ _ _ _ _ _ _ Start time - _ _ : _ _ End time - _ _ : _ _

Find the area by counting the squares :

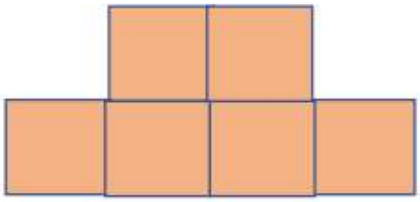

Area :

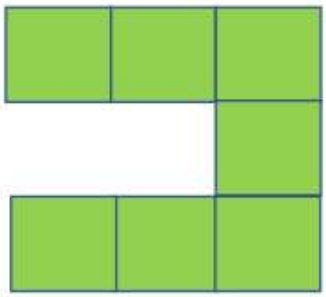

Area :

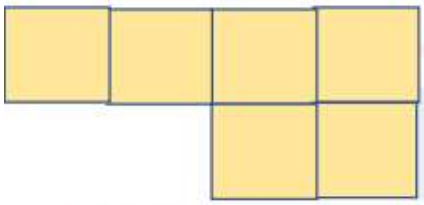

Area :

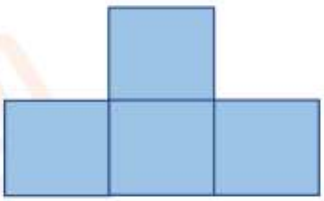

Area :

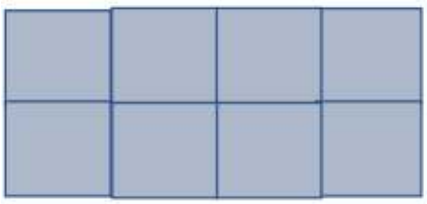

Area :

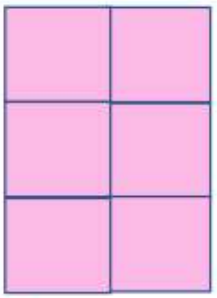

Area :

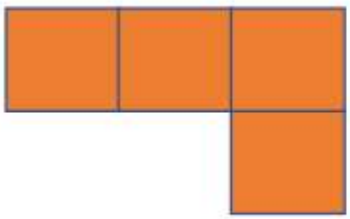

_____

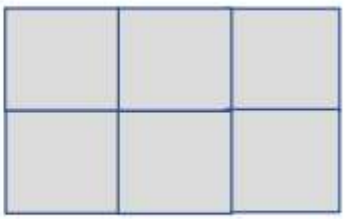

_____

1 2 3 4 5 6 7 8 9