Name - _ _ _ _ _ _ _ _ Start time - _ _ : _ _ End time - _ _ : _ _

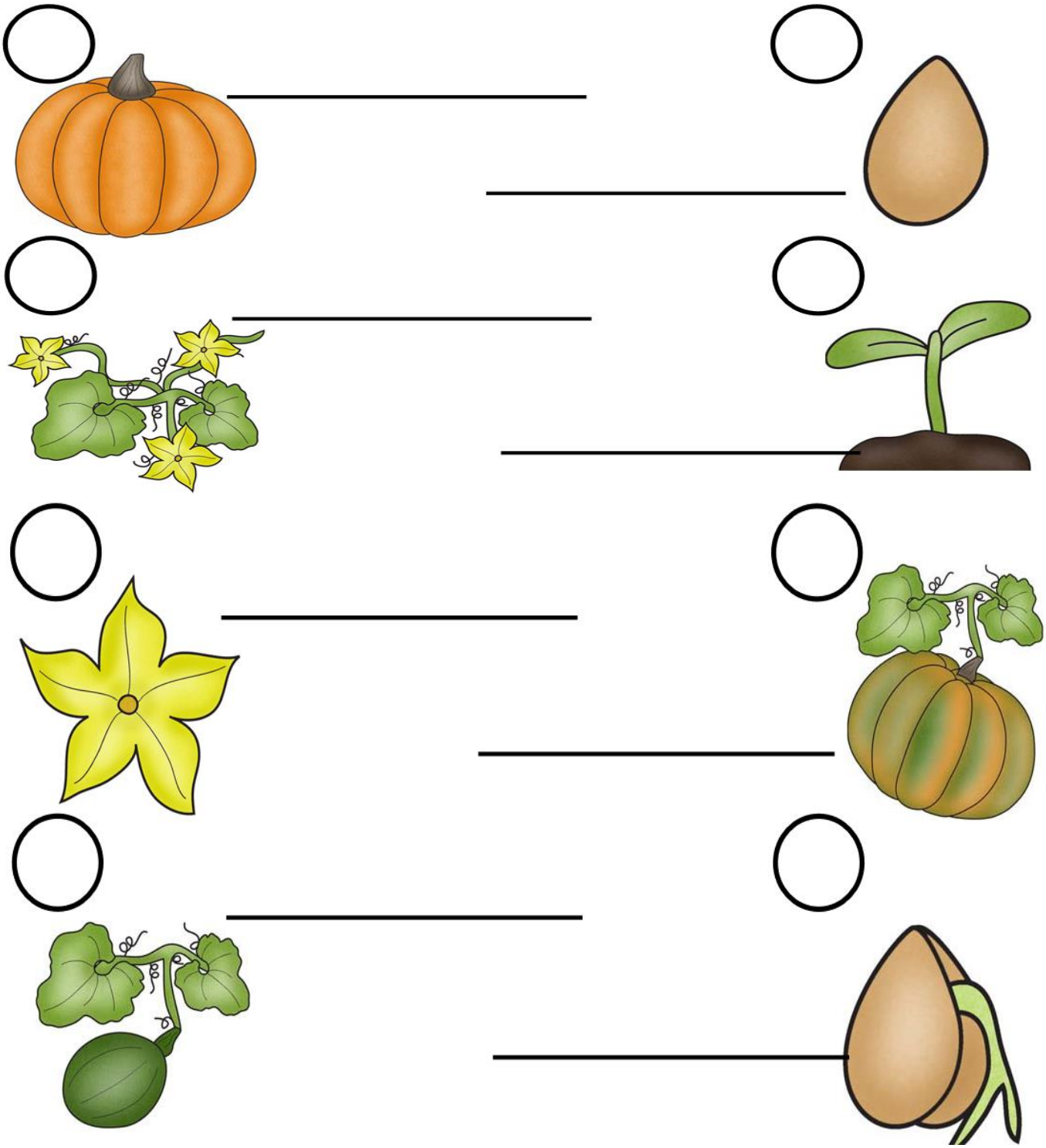

Label each stage of the pumpkin life cycle. Put the numbers 1 through 8 in the circles. Label each with a word or two to describe the stage

a b c d e f g h i j k l m n o p q r s t u v w x y z