Name - _ _ _ _ _ _ _ _ Start time - _ _ : _ _ End time - _ _ : _ _

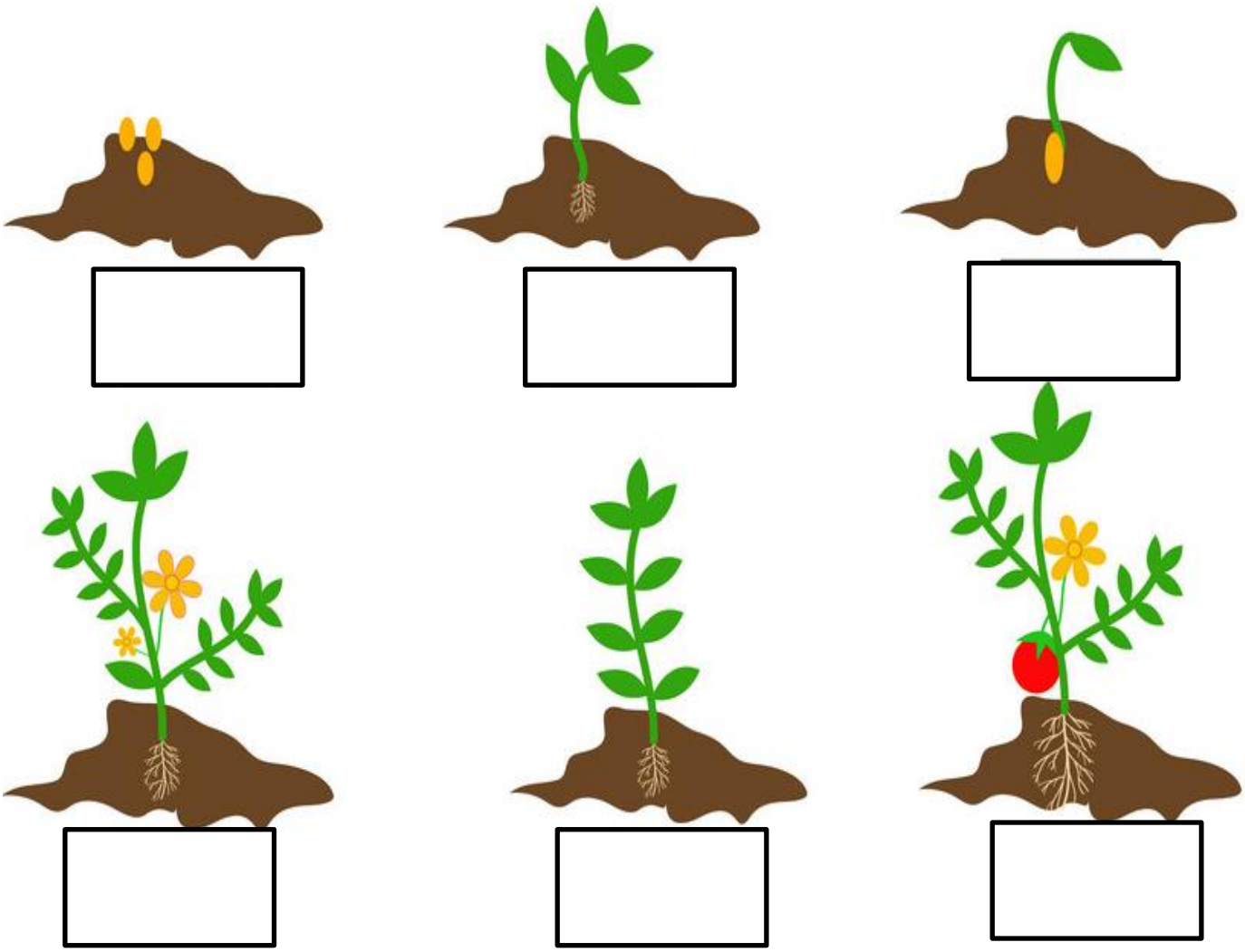

Write numbers 1 to 6 to show the correct order of plant life cycle.

Write a short description of what happens at each stage.

Seed - _____

_____

Flowering - _____

_____

a b c d e f g h i j k l m n o p q r s t u v w x y z