Magnets

Name - _ _ _ _ _ _ _ _ Start time - _ _ : _ _ End time - _ _ : _ _

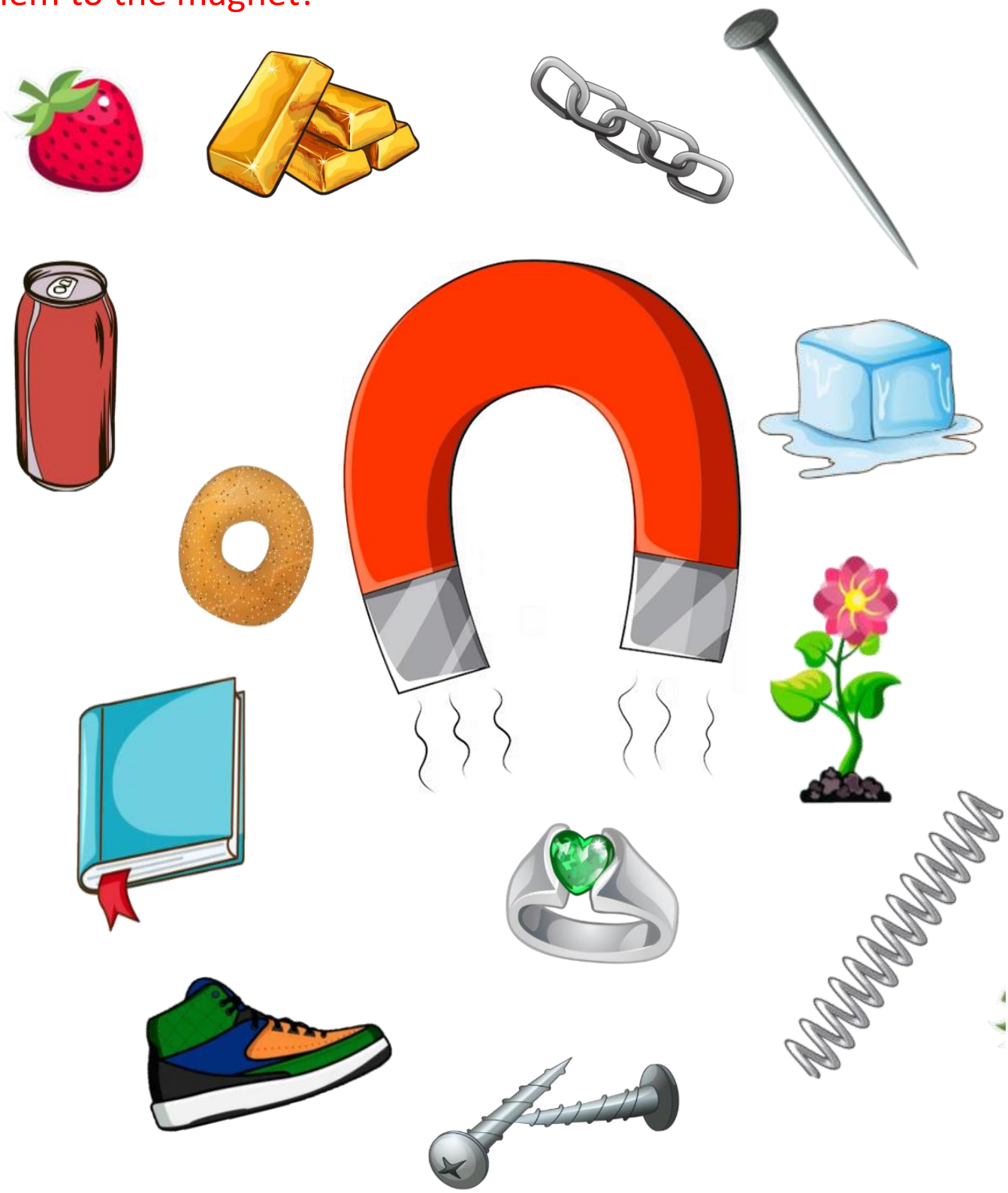

Show which objects the magnet will attract drawing a line from them to the magnet!

a b c d e f g h i j k l m n o p q r s t u v w x y z