Name - _ _ _ _ _ _ _ _ Start time - _ _ : _ _ End time - _ _ : _ _

Look at each pair of magnets. Write whether they attract or repel.

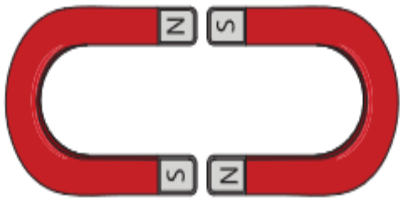

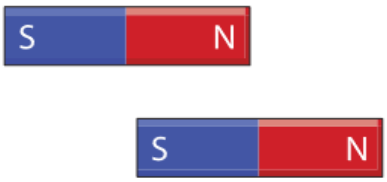

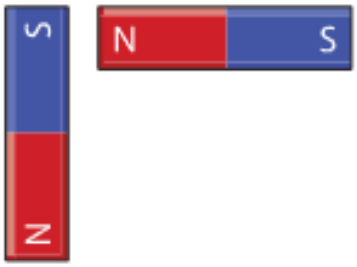

_____ _____ _____

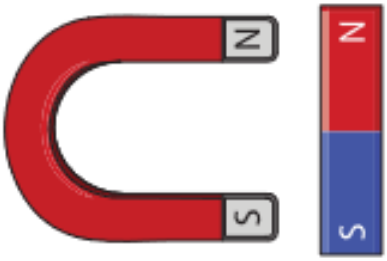

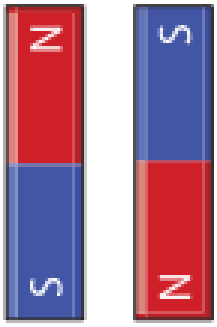

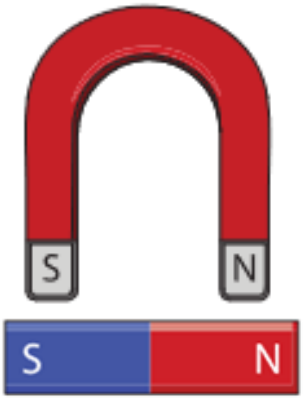

_____ _____ _____

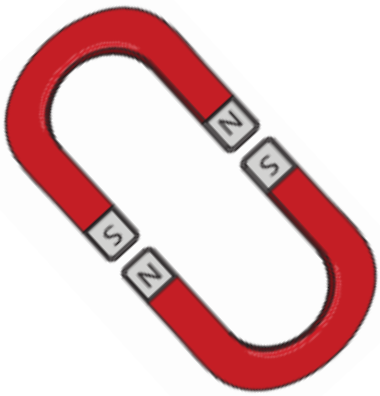

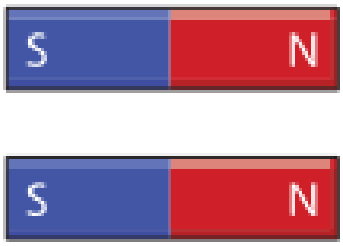

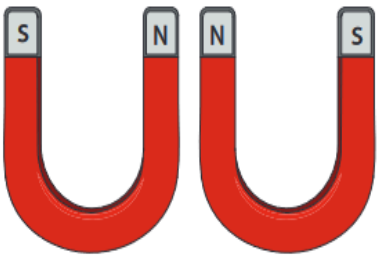

_____ _____ _____

a b c d e f g h i j k l m n o p q r s t u v w x y z