Name - _ _ _ _ _ _ _ _ Start time - _ _ : _ _ End time - _ _ : _ _

Write the name of correct form of energy under each picture.

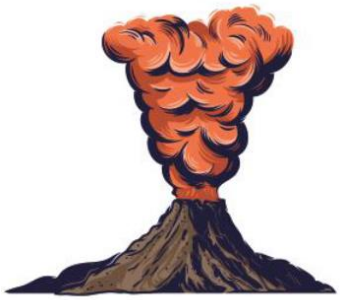

_ _ _ _ _ _ _ _ _

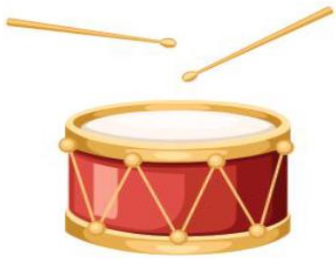

_ _ _ _ _ _ _ _ _

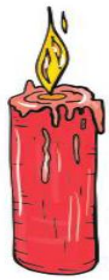

_ _ _ _ _ _ _ _ _

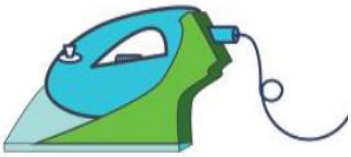

_ _ _ _ _ _ _ _ _

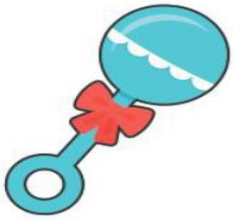

_ _ _ _ _ _ _ _ _

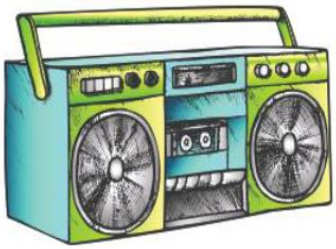

_ _ _ _ _ _ _ _ _

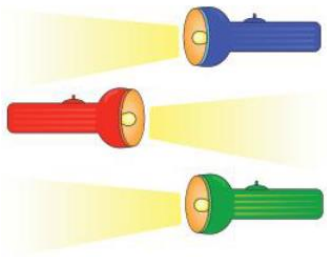

_ _ _ _ _ _ _ _ _

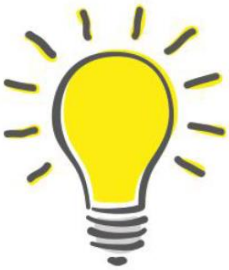

_ _ _ _ _ _ _ _ _

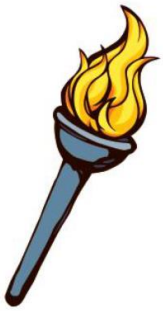

_ _ _ _ _ _ _ _ _

a b c d e f g h i j k l m n o p q r s t u v w x y z