Name - _ _ _ _ _ _ _ _ Start time - _ _ : _ _ End time - _ _ : _ _

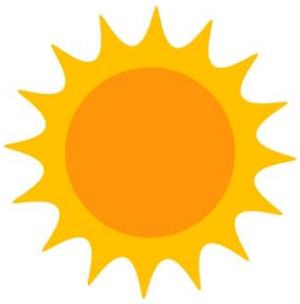

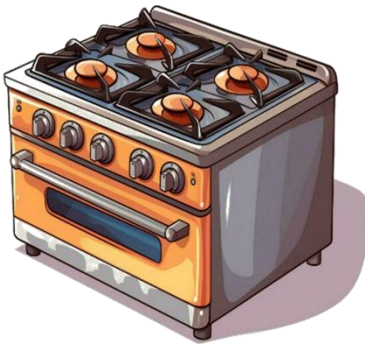

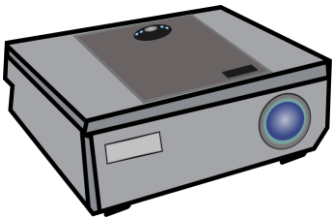

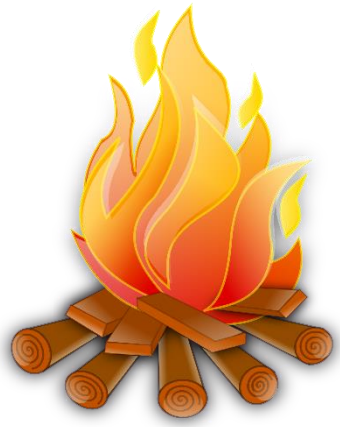

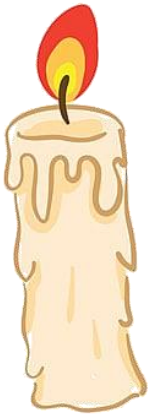

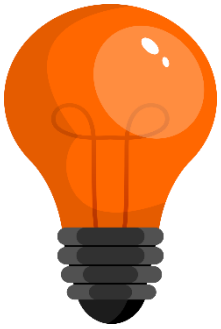

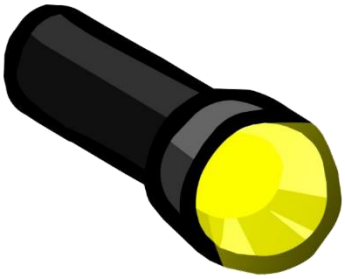

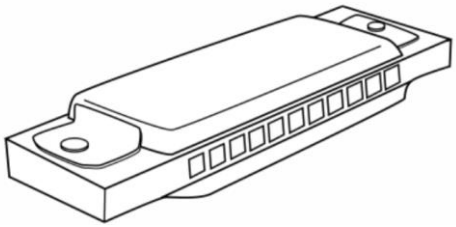

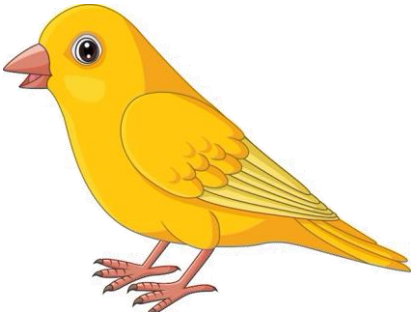

Write man-made or natural under each energy source.

a b c d e f g h i j k l m n o p q r s t u v w x y z