













Name - \_\_\_\_\_

Start time - \_\_\_\_ : \_\_\_\_

End time - \_\_\_\_ : \_\_\_\_

Complete the following multiplication.



1

2

3

4

5

6

7

8

9