Name - _ _ _ _ _ _ _ _ _ Start time - _ _ : _ _ End time - _ _ : _ _

Complete the following multiplication.

7 × 7 = _____

7 × 3 = _____

7 × 8 = _____

7 × 4 = _____

7 × 1 = _____

7 × 5 = _____

7 × 10 = _____

7 × 6 = _____

7 × 11 = _____

7 × 2 = _____

7 × 8 = _____

7 × 12 = _____

1 2 3 4 5 6 7 8 9