Simple machine

Name - _ _ _ _ _ _ _ _ Start time - _ _ : _ _ End time - _ _ : _ _

Using the word bank, identify the type of simple machine associated with each object.

Pulley, lever, wheel and axle, wedge, screw, inclined Plane

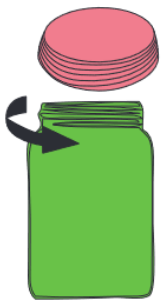

_ _ _ _ _ _ _ _ _ _ _ _

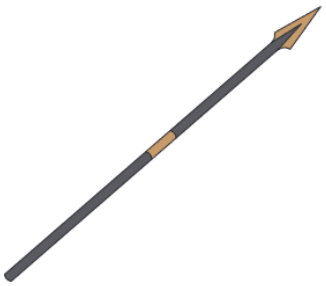

_ _ _ _ _ _ _ _ _ _ _ _

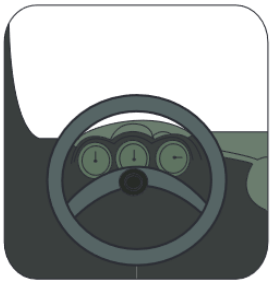

_ _ _ _ _ _ _ _ _ _ _ _

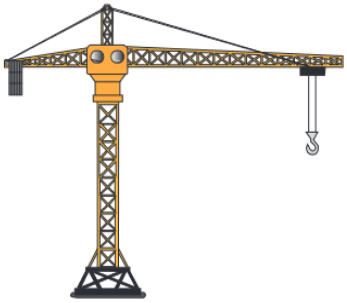

_ _ _ _ _ _ _ _ _ _ _ _

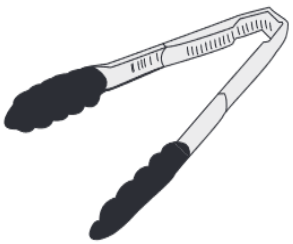

_ _ _ _ _ _ _ _ _ _ _ _

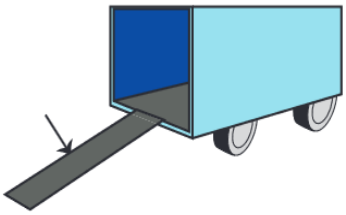

_ _ _ _ _ _ _ _ _ _ _ _

A simple machine is a tool that makes work easier. Look around your house or classroom and name three simple machines you can find. Draw or write their names.

1.

3.

2.

4.

a b c d e f g h i j k l m n o p q r s t u v w x y z