Name - _ _ _ _ _ _ _ _ Start time - _ _ : _ _ End time - _ _ : _ _

Share the apples into equally to know the number is odd or even :

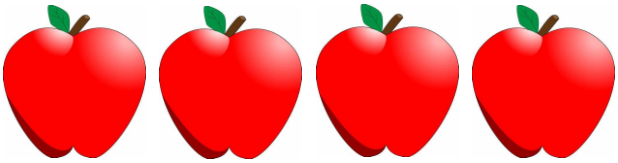	4	Even number
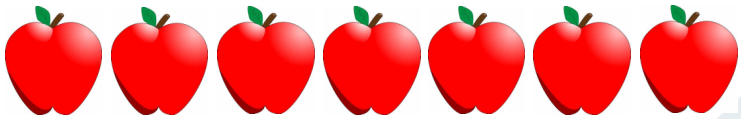		
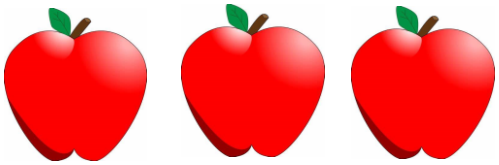		
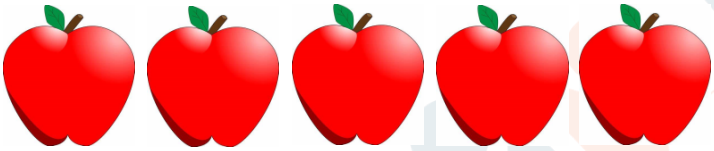		
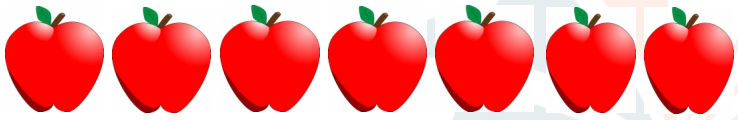		
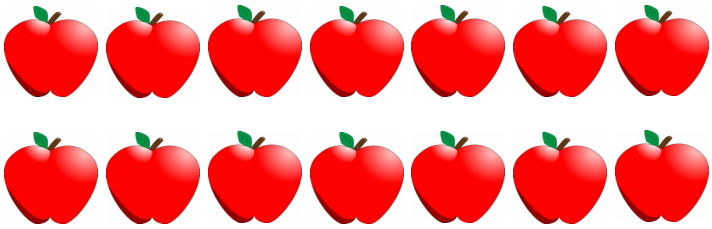		
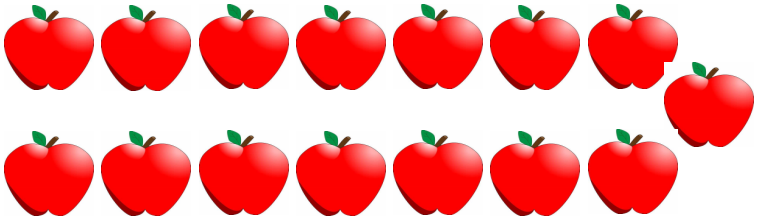		

1 2 3 4 5 6 7 8 9