Name - _ _ _ _ _ _ _ _ Start time - _ _ : _ _ End time - _ _ : _ _

## Write the names of the 2D shapes :

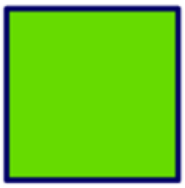

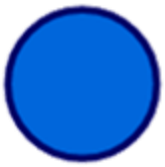

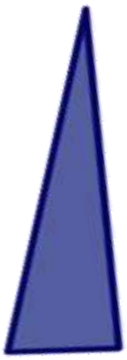

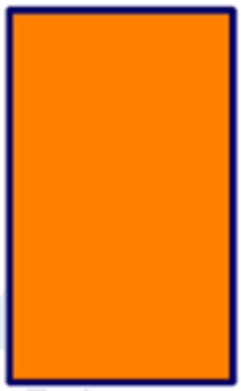

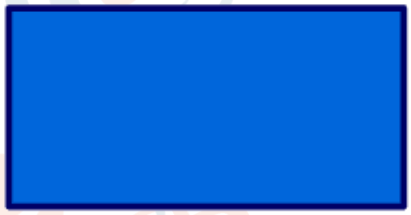

CHALLENGE

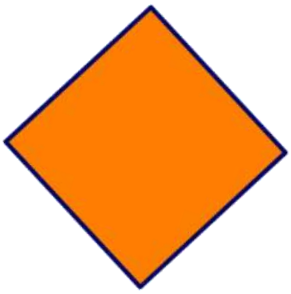

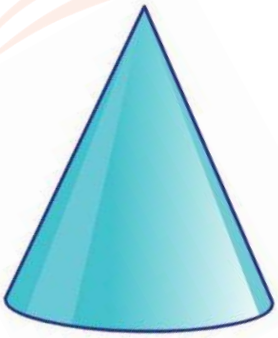

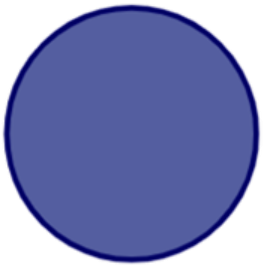

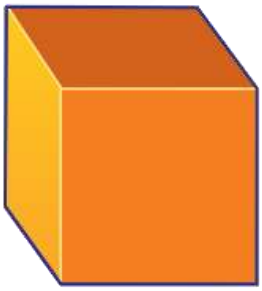

1 2 3 4 5 6 7 8 9