2D Shapes

Name - _ _ _ _ _ _ _ _ Start time - _ _ : _ _ End time - _ _ : _ _

Which one is square ?

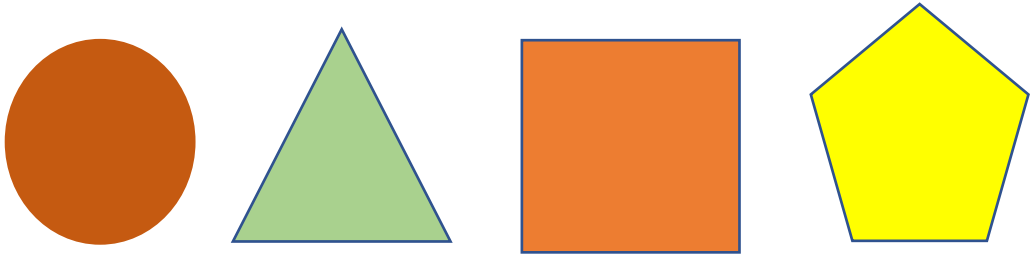

Which one is circle ?

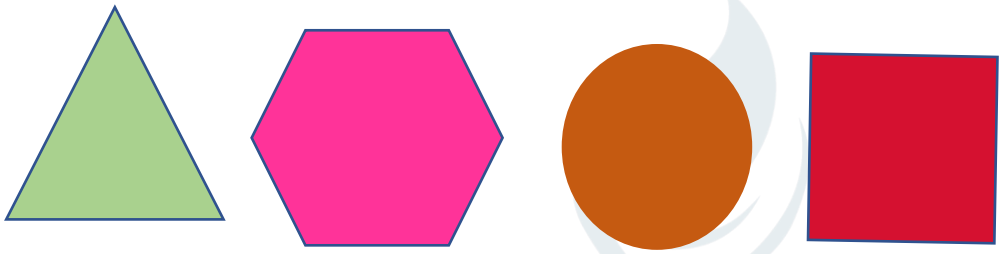

Which one is pentagon ?

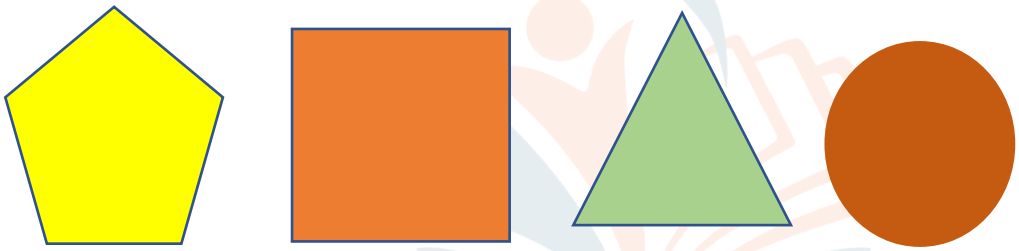

Which one is rectangle ?

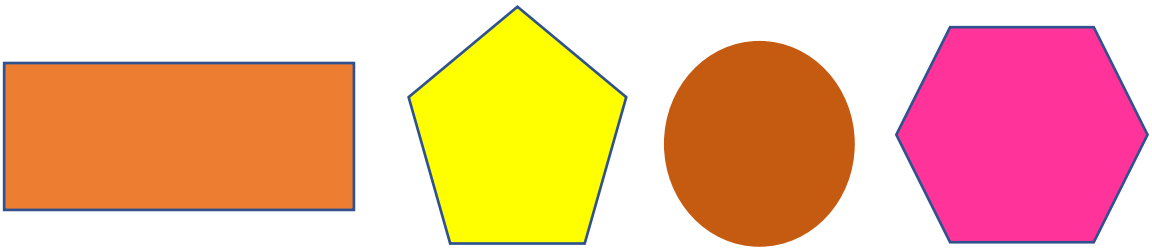

Which one is a triangle ?

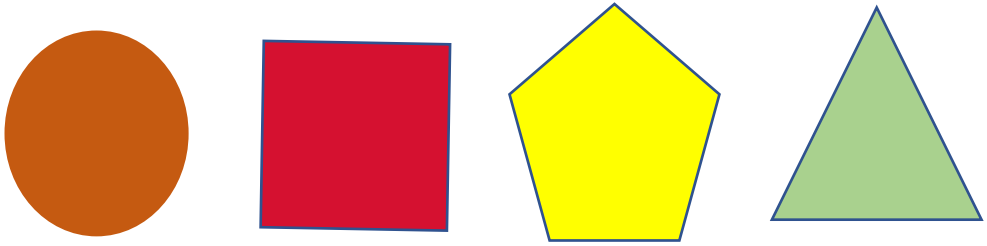

1 2 3 4 5 6 7 8 9