Enlargements

Name - _ _ _ _ _ _ _ _ Start time - _ _ : _ _ End time - _ _ : _ _

Solve the following

1.

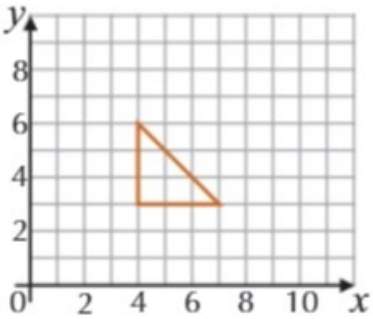

Enlarge the triangle on the axes on the right by scale factor 2 with centre of enlargement (2, 2).

2. Copy the diagrams below and enlarge each shape by scale factor 2 with centre of enlargement (0, 0).

a)

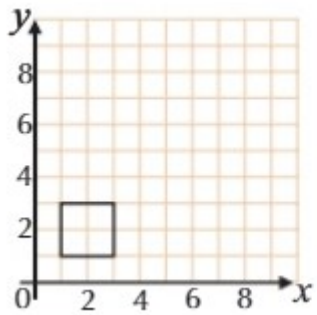

b)

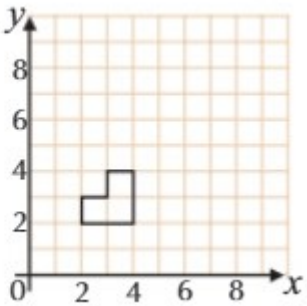

c)

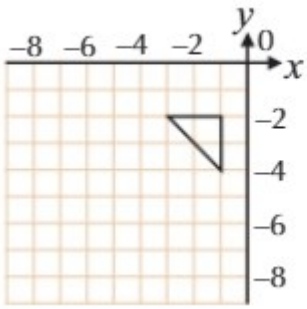

d)

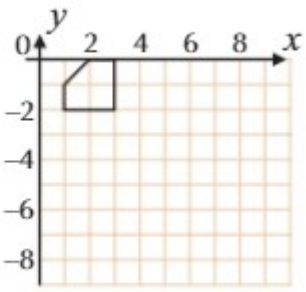

3.

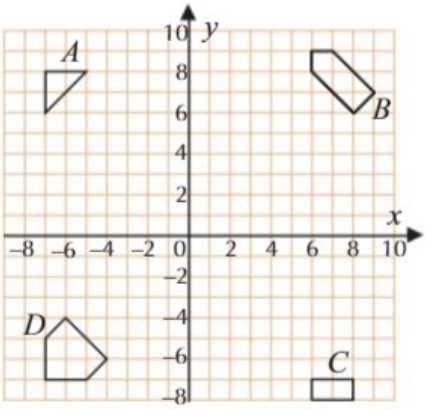

Copy the diagram on the right.
   a) Enlarge A by scale factor 2 with centre of enlargement (-8, 9).
   b) Enlarge B by scale factor 2 with centre of enlargement (9, 9).
   c) Enlarge C by scale factor 3 with centre of enlargement (9, -8).
   d) Enlarge D by scale factor 4 with centre of enlargement (-8, -8).

1 2 3 4 5 6 7 8 9