Name - _ _ _ _ _ _ _ _ Start time - _ _ : _ _ End time - _ _ : _ _

Solve the following questions :

1.

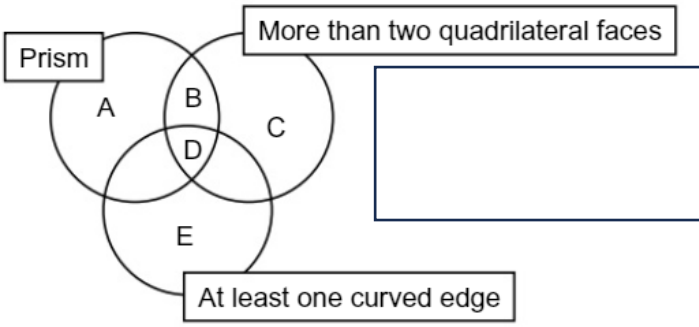

Eliza is sorting solid shapes using a Venn diagram. In which section would she place a cuboid ? Circle the correct answer.

   A B C D E

2.

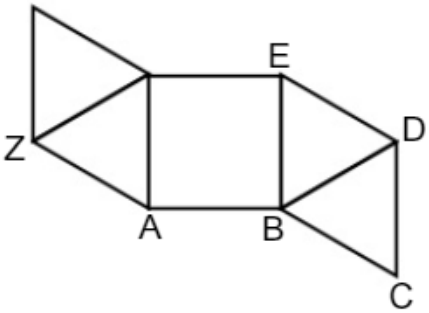

Kary folds this net to make a 3D Shape. Which point joins to corner Z ? Circle the correct answer.

   A B C D E

3.

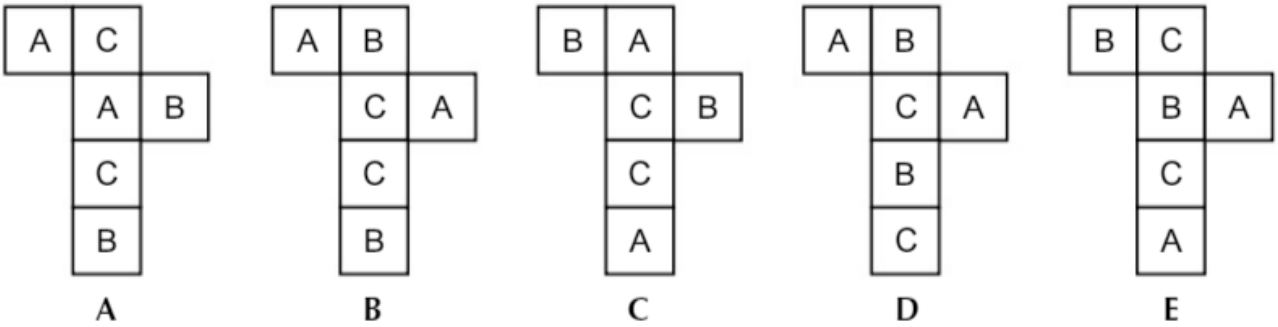

Kate wants to make a cube where all the opposite faces have the same letter. Which net must she use ? Circle the correct answer.

4.

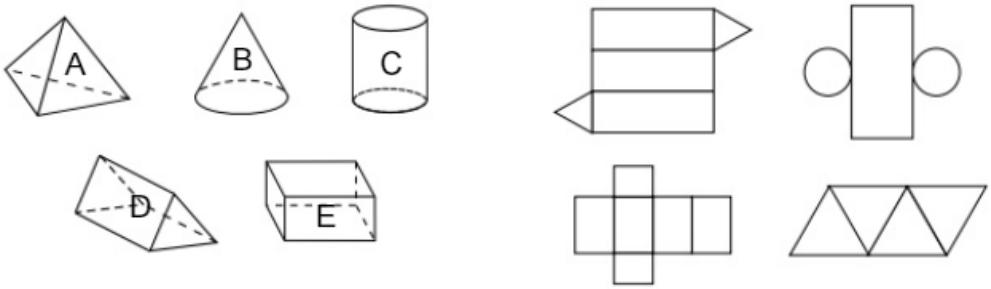

Each of these nets can make one of the 3D shapes A-E. Which 3D shape does not have a matching net ? Circle the correct answer.

1 2 3 4 5 6 7 8 9