Name - _ _ _ _ _ _ _ _ Start time - _ _ : _ _ End time - _ _ : _ _

Fill in the blanks with the correct diagraph.

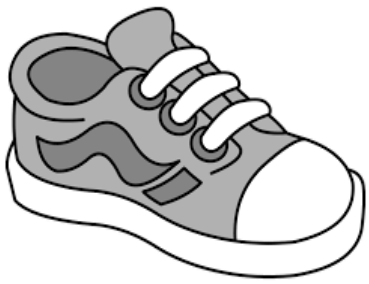

__ ____ oe

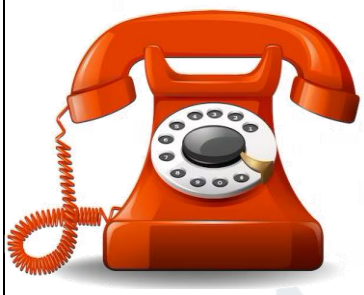

__ ____ one

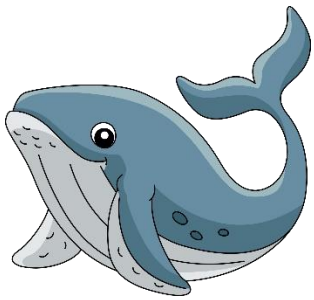

__ ____ ale

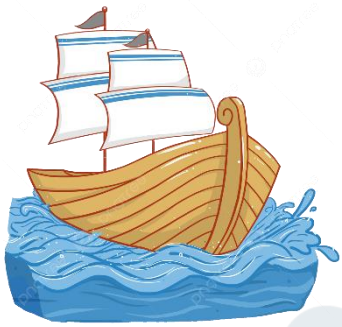

__ ____ ip

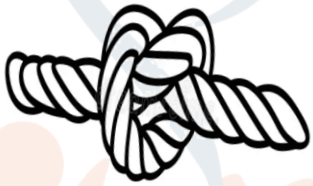

__ ____ ot

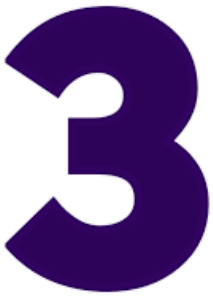

__ ____ree

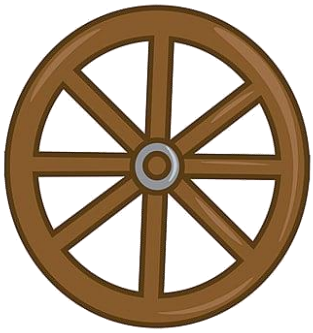

__ ____ eel

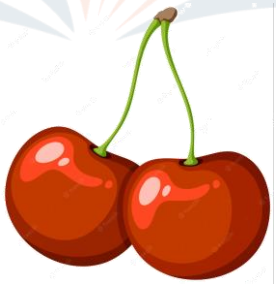

__ ____ erry

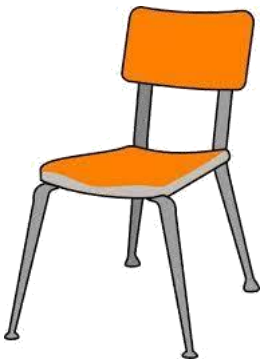

__ ____ air

a b c d e f g h i j k l m n o p q r s t u v w x y z