Name - _ _ _ _ _ _ _ _ Start time - _ _ : _ _ End time - _ _ : _ _

Calculate the percentage of the shaded region for each figure :

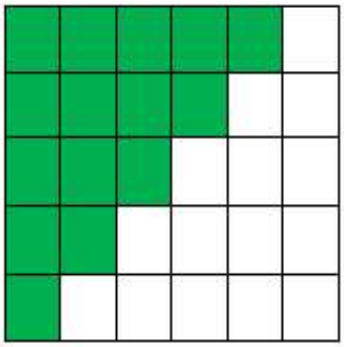

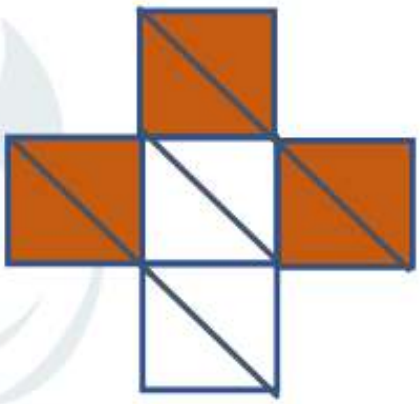

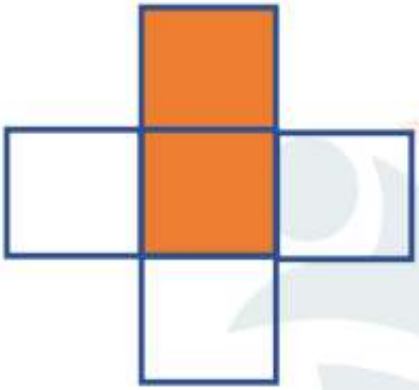

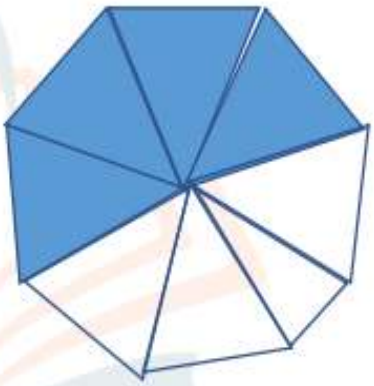

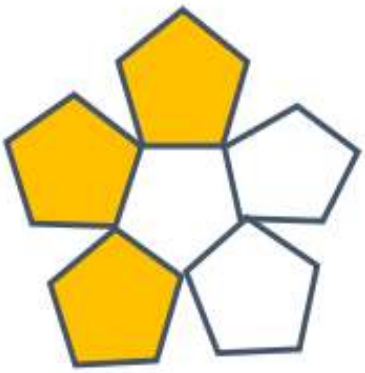

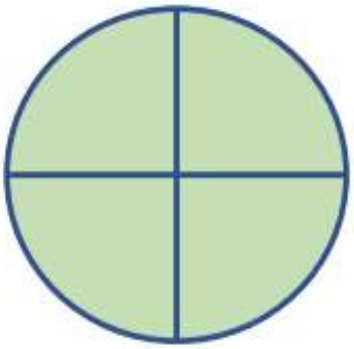

1 2 3 4 5 6 7 8 9