Symmetry

Name - _ _ _ _ _ _ _ _ Start time - _ _ : _ _ End time - _ _ : _ _

How many lines of symmetry does each shape have?

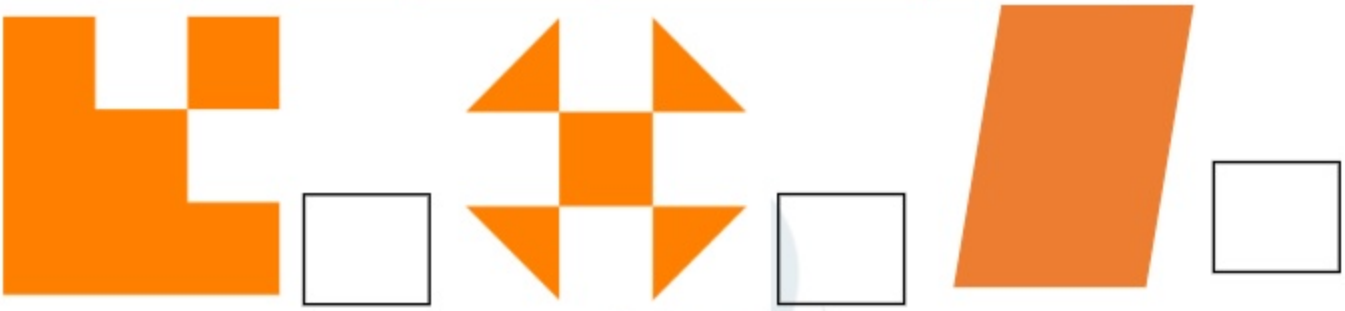

Reflect these designs in the dotted line:

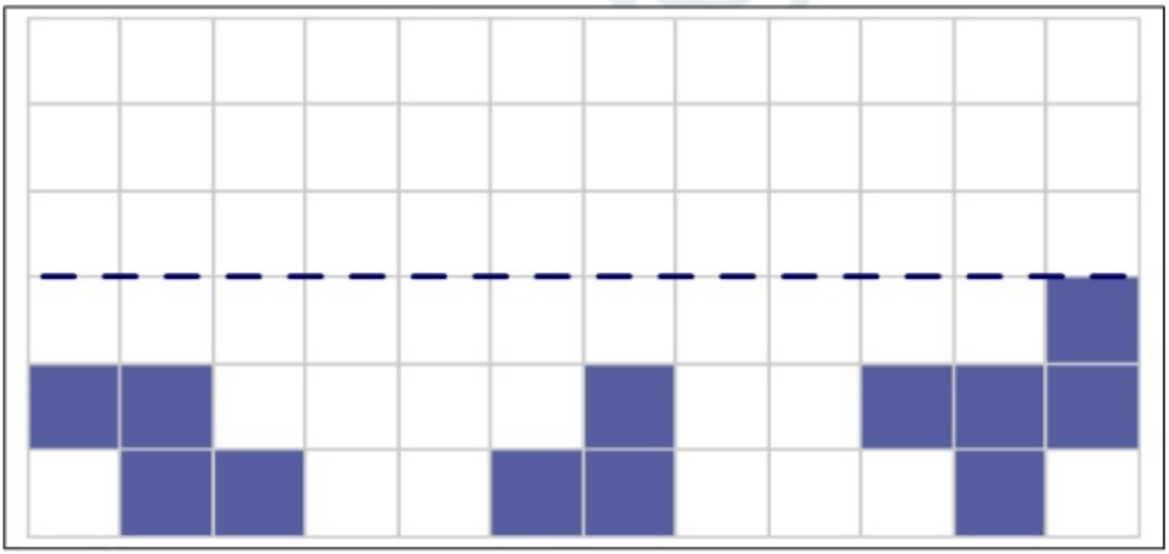

CHALLENGE

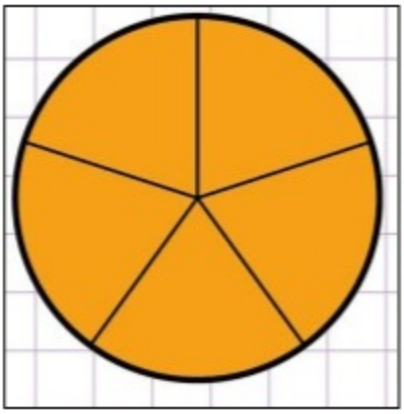

This image has rotational symmetry. What is the smallest number of degrees you need to rotate for the image to look the same?

_____

_____

_____

1 2 3 4 5 6 7 8 9