Name - _ _ _ _ _ _ _ _ Start time - _ _ : _ _ End time - _ _ : _ _

Solve the following:

1.

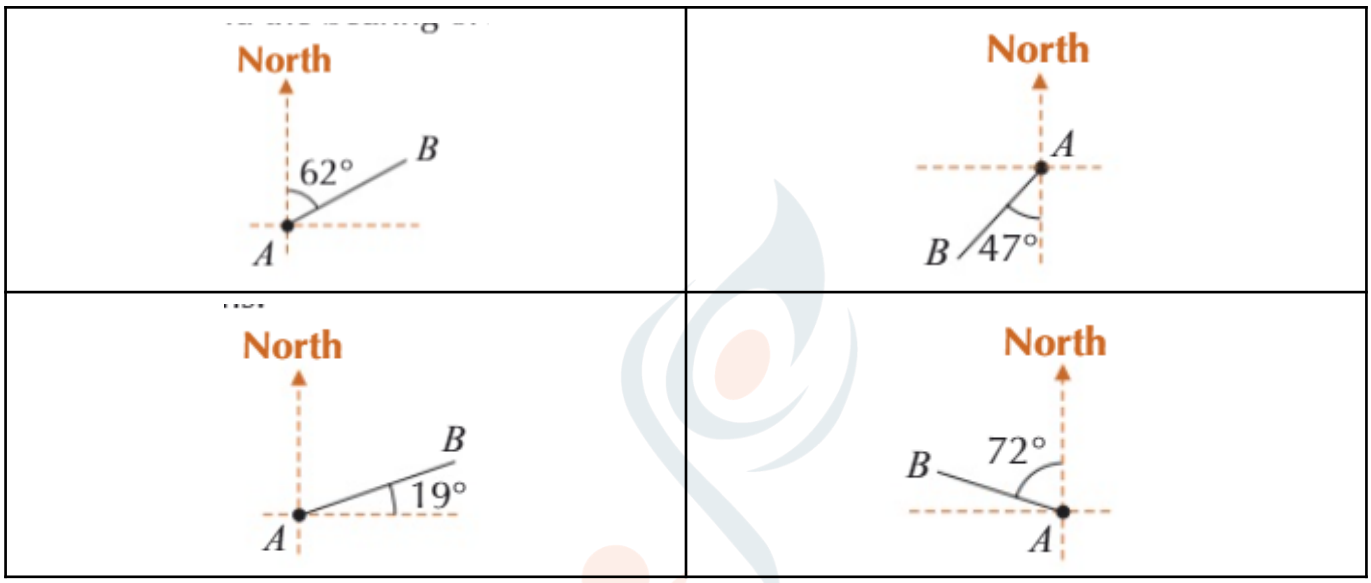

Find the bearing of B from A in the following diagrams.

2.

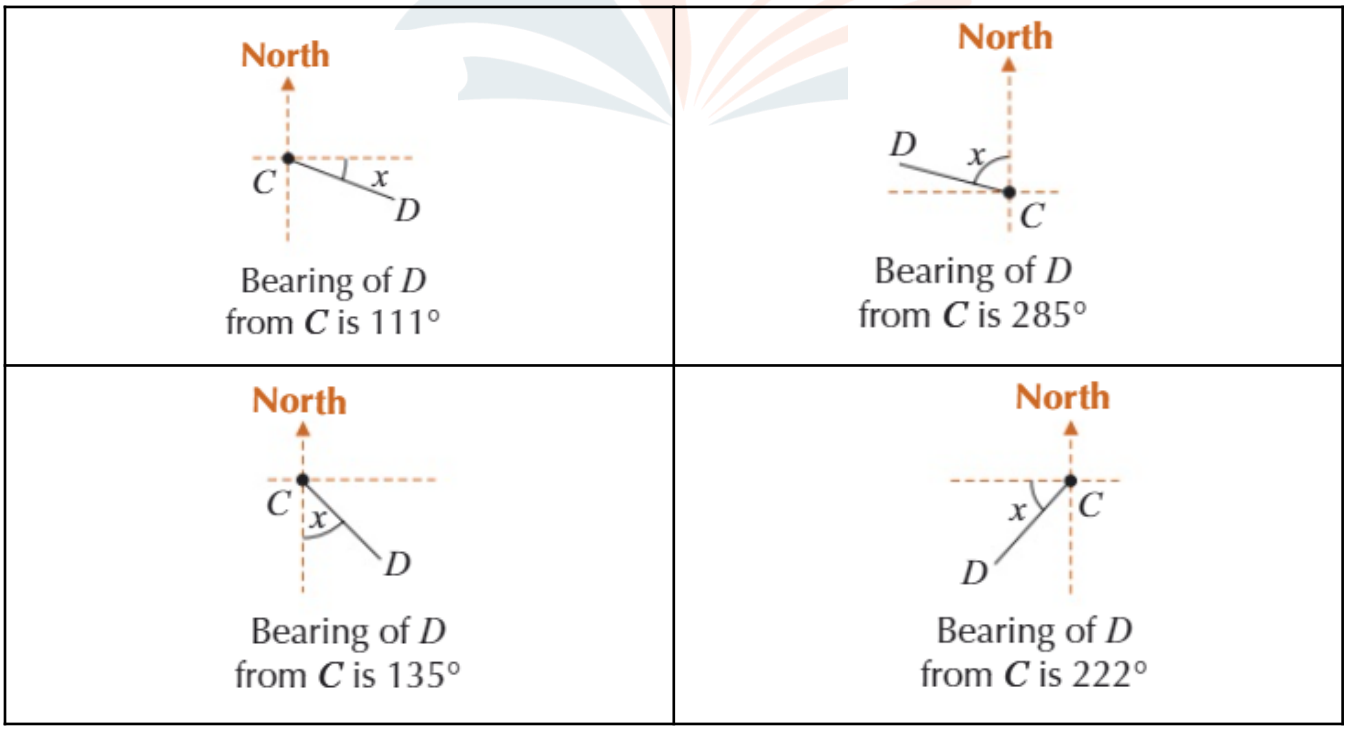

Find the size of angle x in each of the following diagrams using the information given.